the National Parent Forum of Scotland

count on us

inspire.innovate.educate

Learning Together

Online Numeracy and Mathematics sessions for parents to support Learning at Home

With support from Education Scotland and Scottish Government, building on themes emerging from the 'Making Maths Count' Group report

Education Scotland Foghlam Alba

Scottish Government Riaghaltas na h-Alba gov.scot

MAKING MATHS COUNT

count on us

inspire.innovate.educate

Learning Together Session 5

Thursday 18th June 10:00

Decimals

#npfsmaths

Twitter : @CountOnUsEd

Learning Together Session 5
Decimals:

- What is a decimal
- Place value
- Understanding decimals
- Decimals link to fractions
- Ordering decimals

What is a decimal?

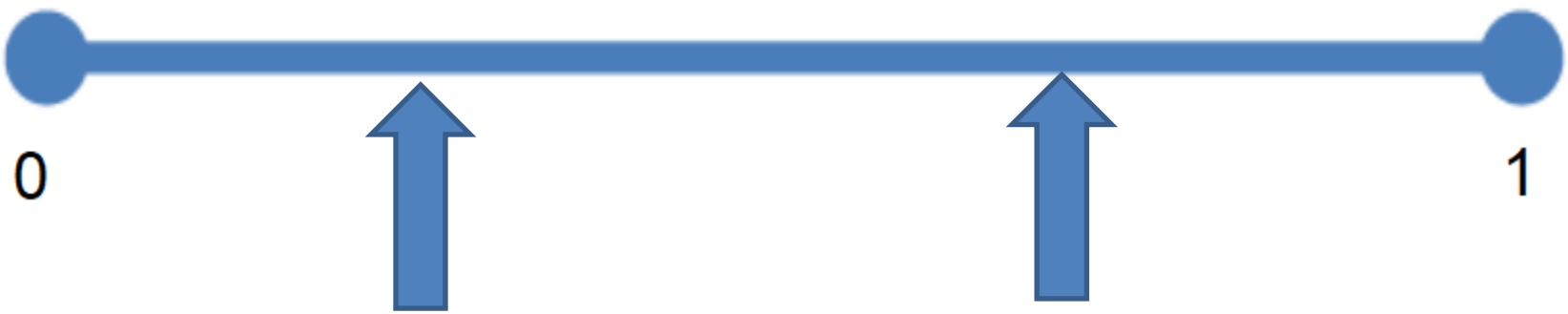

What is a decimal?

Decimals are numbers that exist between whole numbers.

What is a decimal?

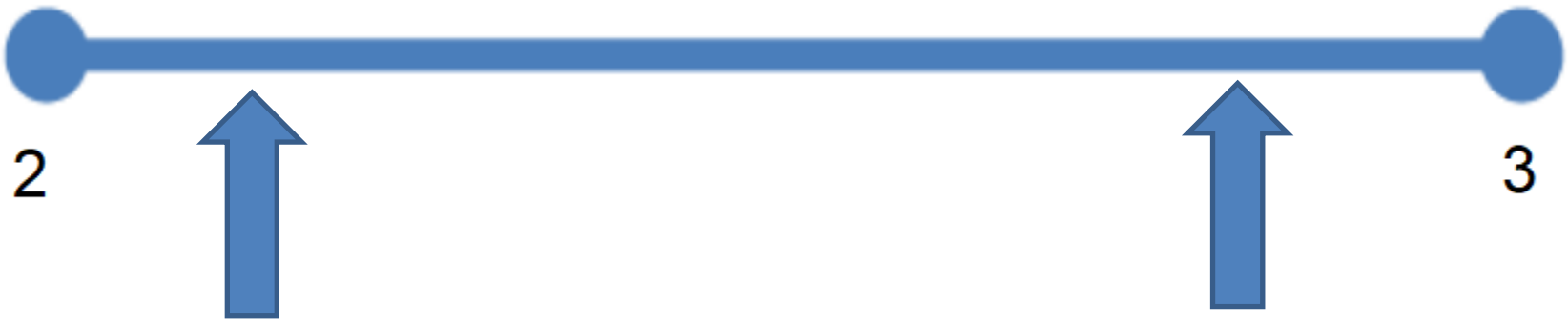

Decimals are numbers that exist between whole numbers.

What is a decimal?

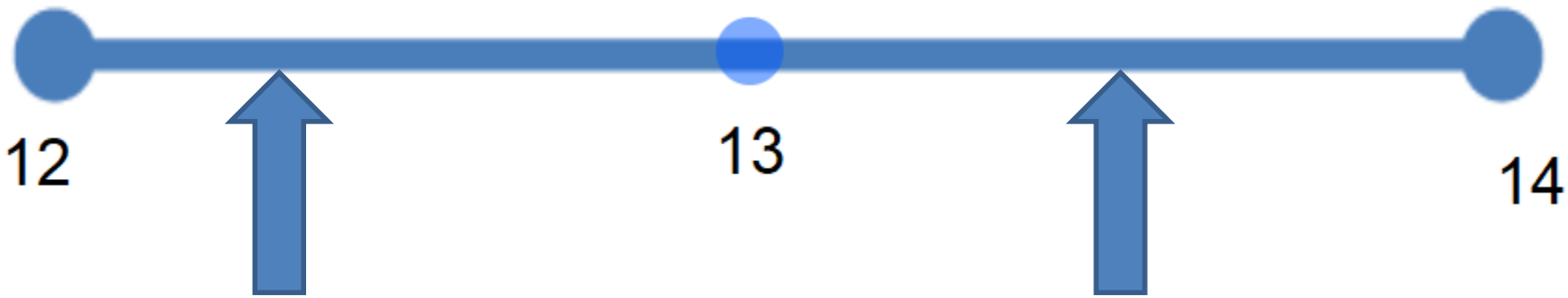

Decimals are numbers that exist between whole numbers.

How many coloured blocks are there

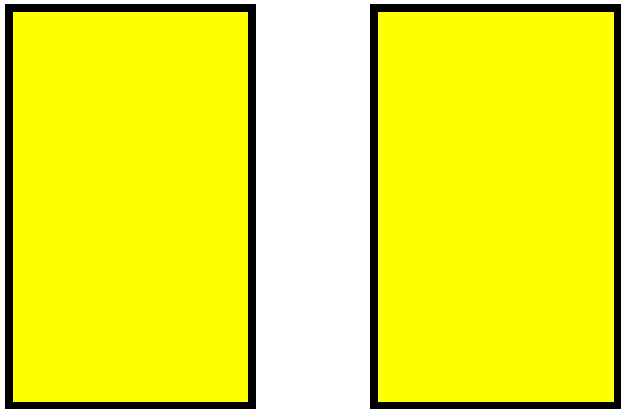

2

How many coloured blocks are there

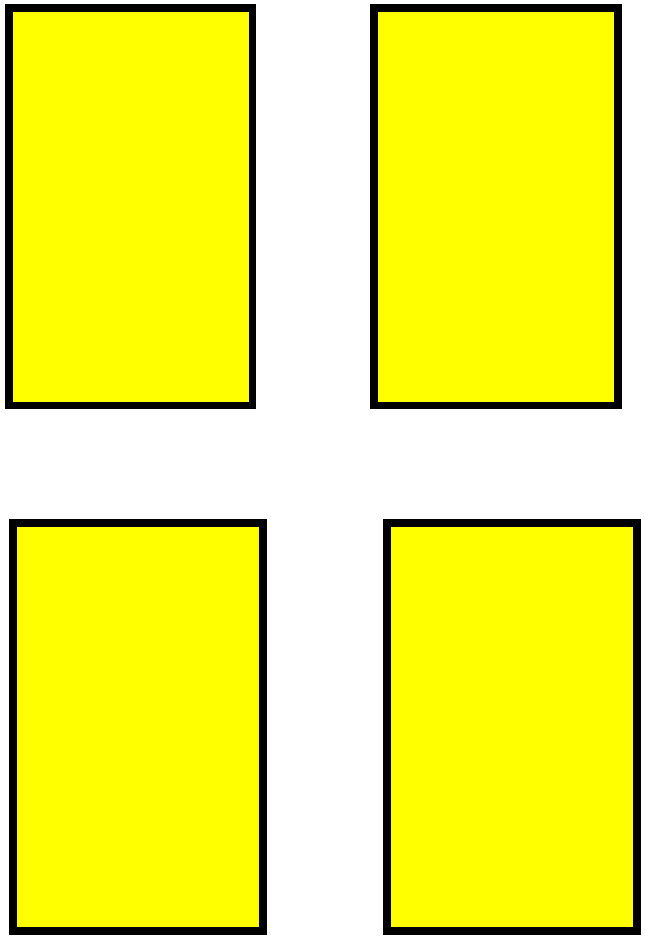

4

How many coloured blocks are there

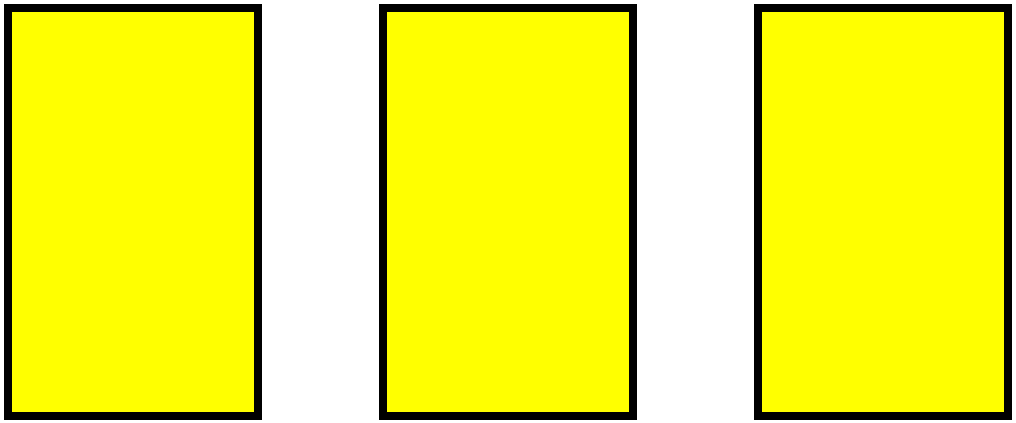

3

How many coloured blocks are there

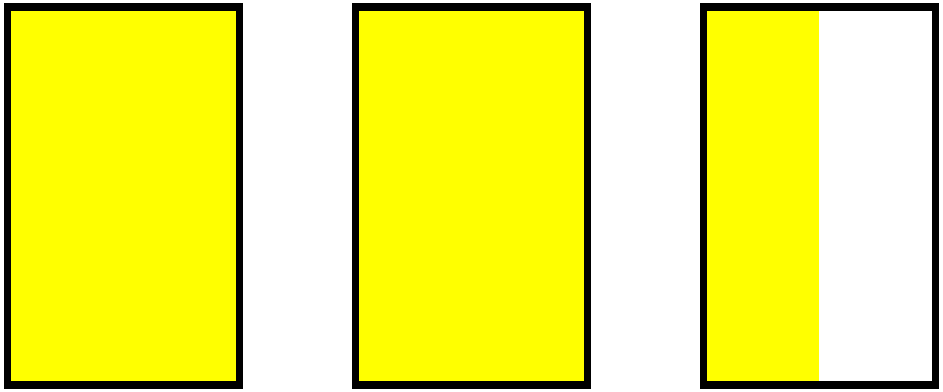

$$2\frac{1}{2}$$

How many coloured blocks are there

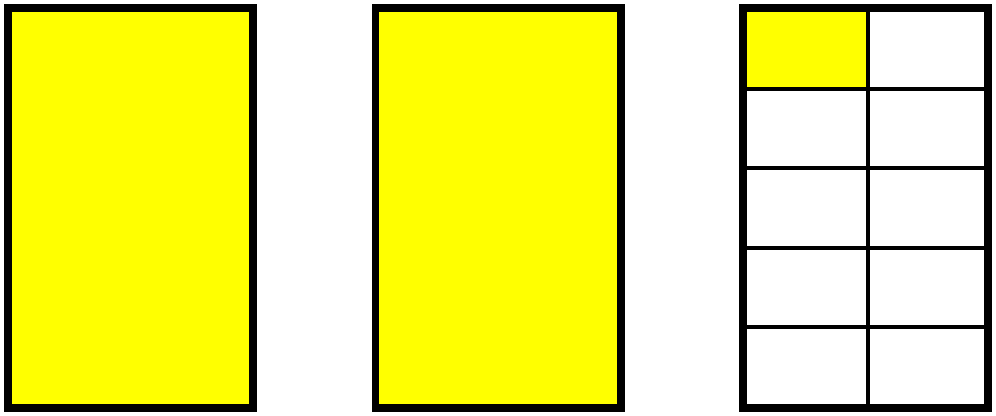

$$2\frac{1}{10}$$

What decimal fraction is shaded

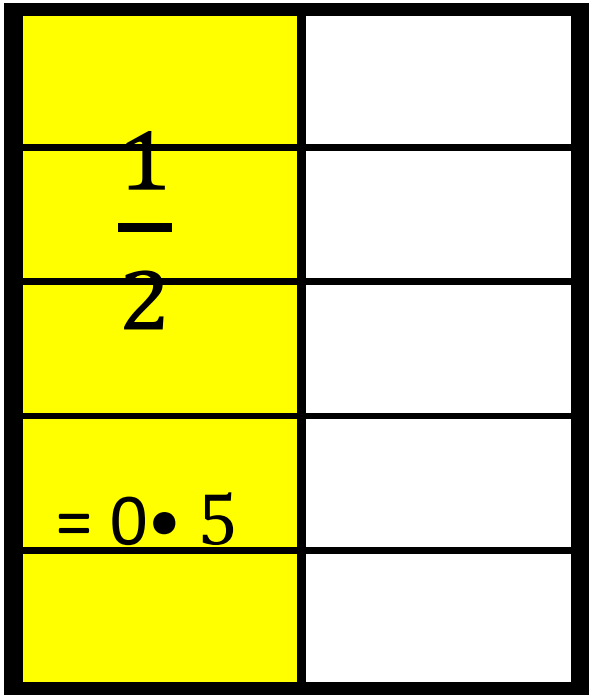

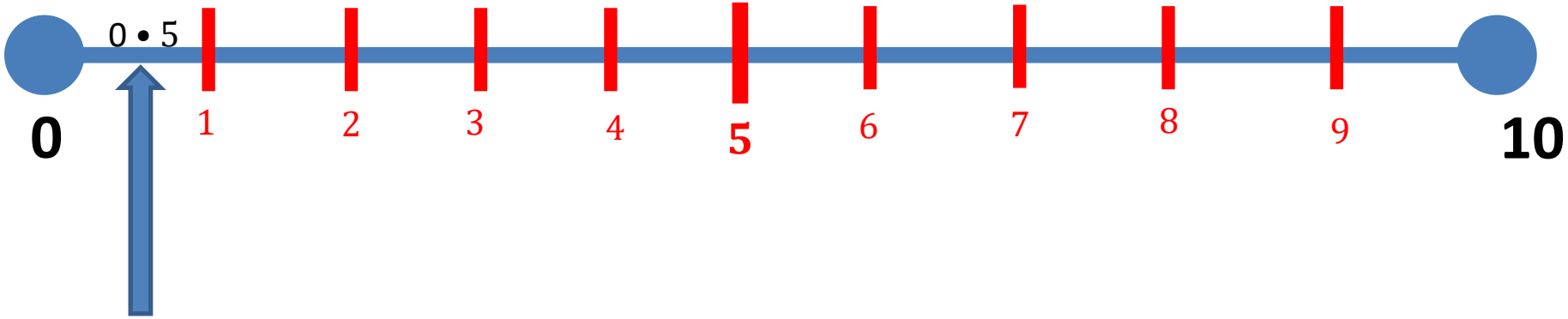

$$\frac{1}{2} = 0 \bullet 5$$

$$\frac{5}{10} = 0 \bullet 5$$

What decimal fraction is shaded

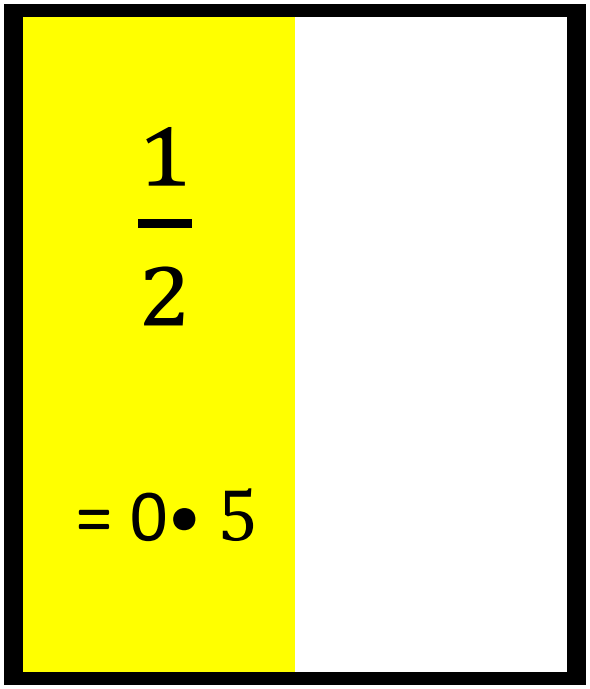

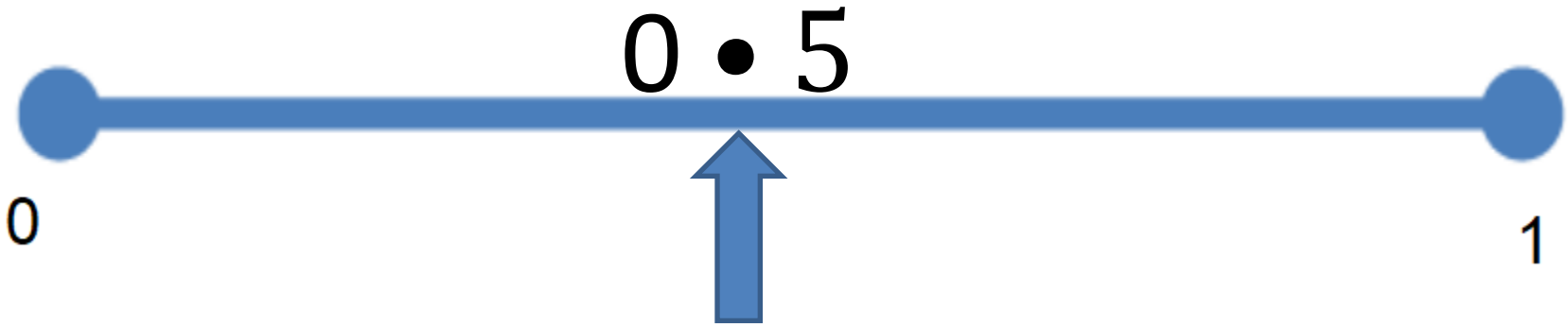

How many coloured blocks are there

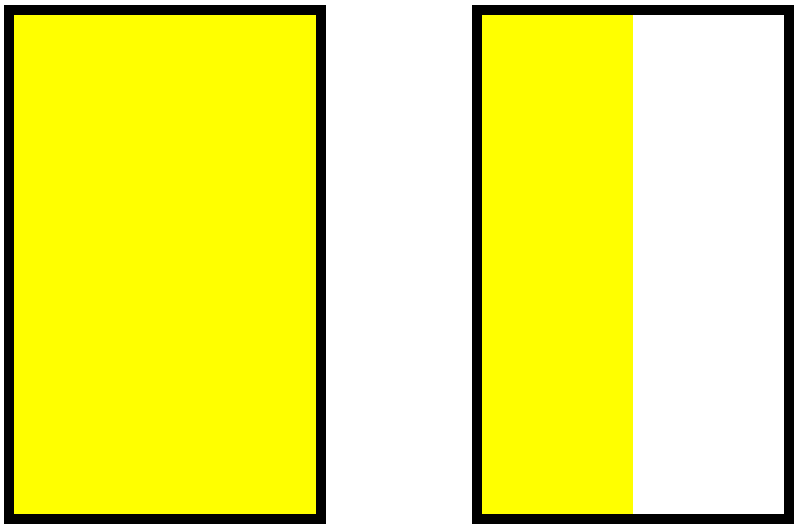

$$1\frac{1}{2} = 1 \bullet 5$$

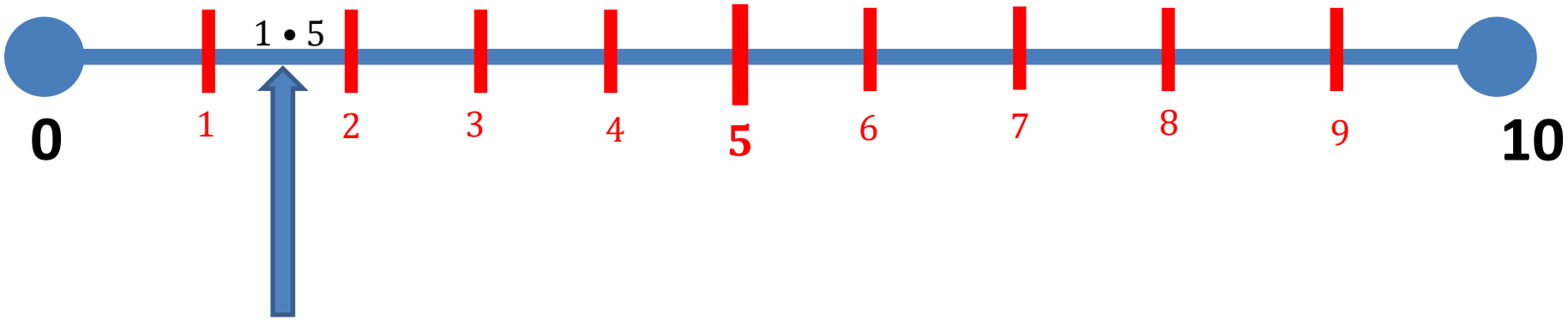

The decimal point separates the whole number part from the fractional part

How many coloured blocks are there

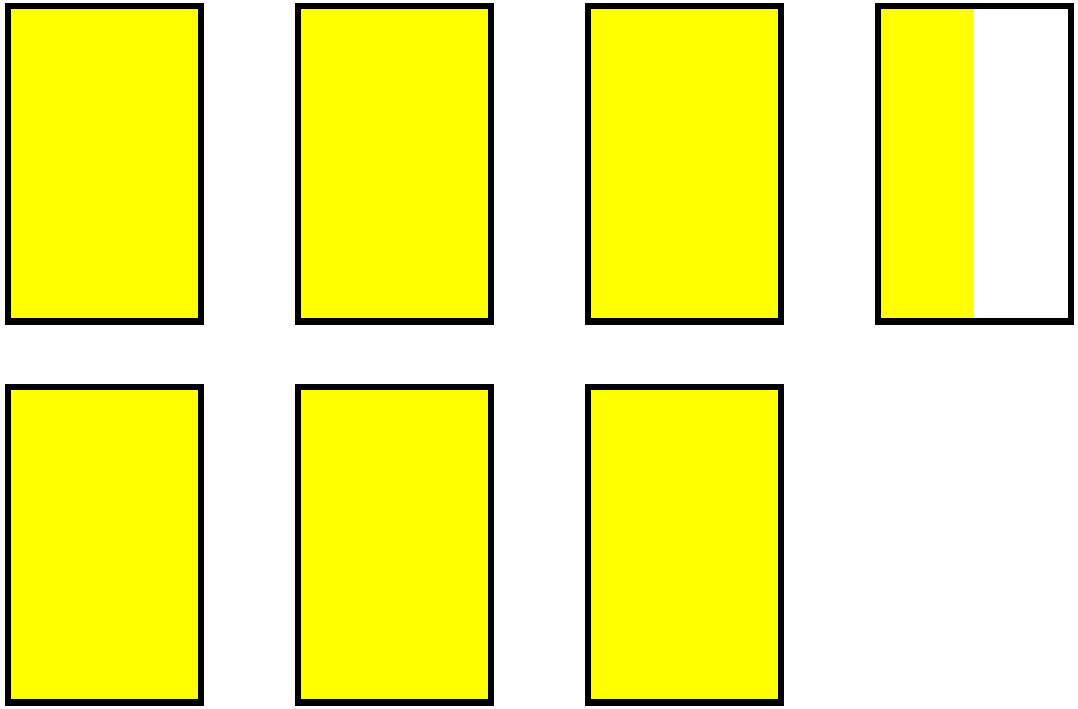

$$6\frac{1}{2} = 6 \bullet 5$$

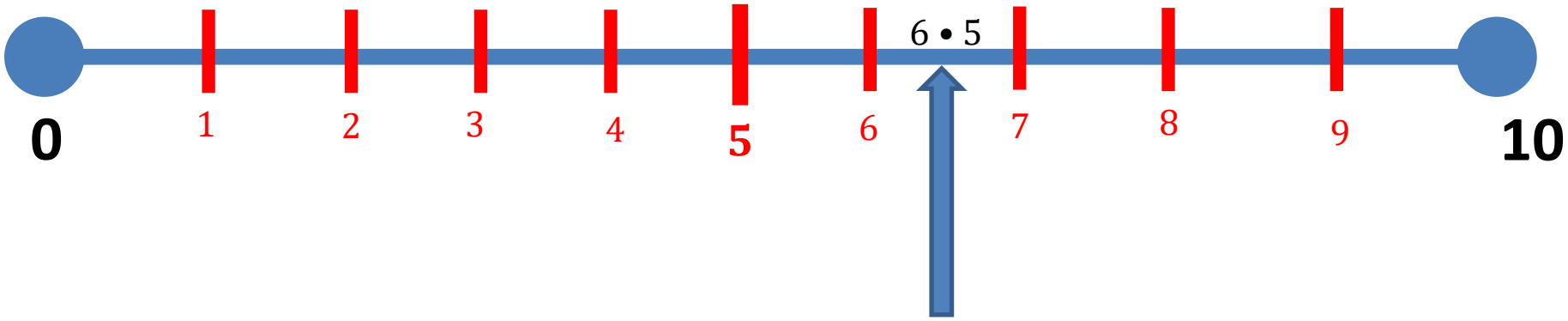

1

=0.1

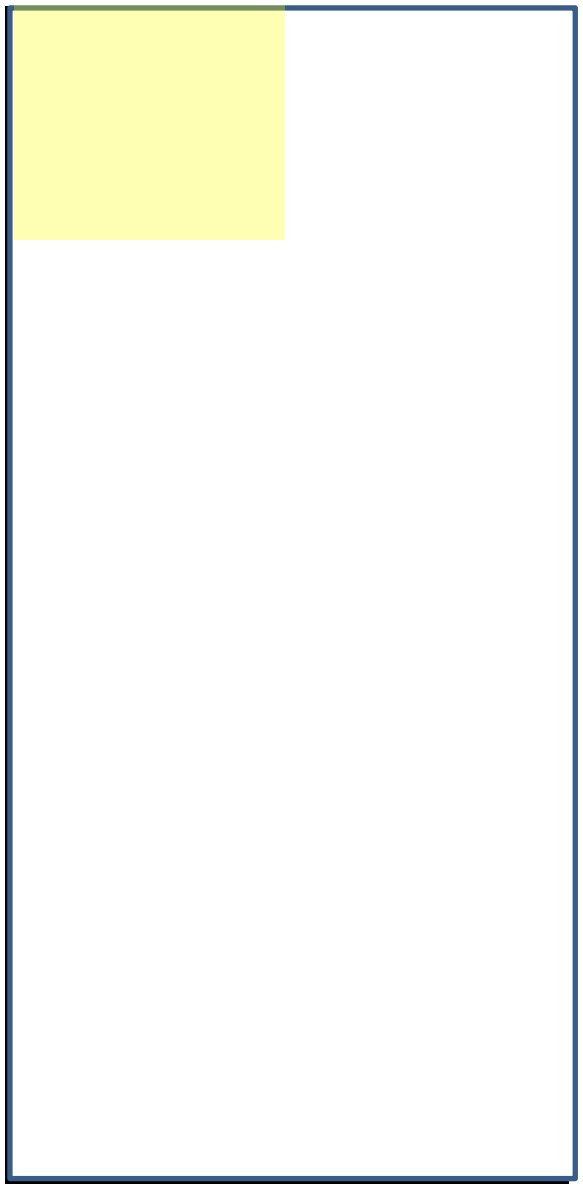

Ones	Tenths
0 .	1

CountOnUsEd

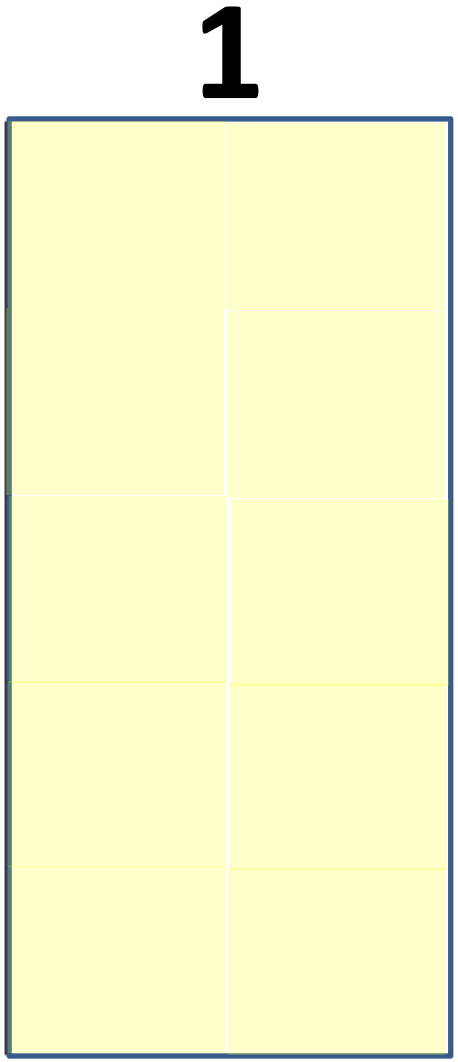

$\frac{1}{10} = 0 \bullet 1$ $\frac{6}{10} = 0 \bullet 6$

$\frac{2}{10} = 0 \bullet 2$ $\frac{7}{10} = 0 \bullet 7$

$\frac{3}{10} = 0 \bullet 3$ $\frac{8}{10} = 0 \bullet 8$

$\frac{4}{10} = 0 \bullet 4$ $\frac{9}{10} = 0 \bullet 9$

$\frac{5}{10} = 0 \bullet 5$ $\frac{10}{10} = 1 \bullet 0$

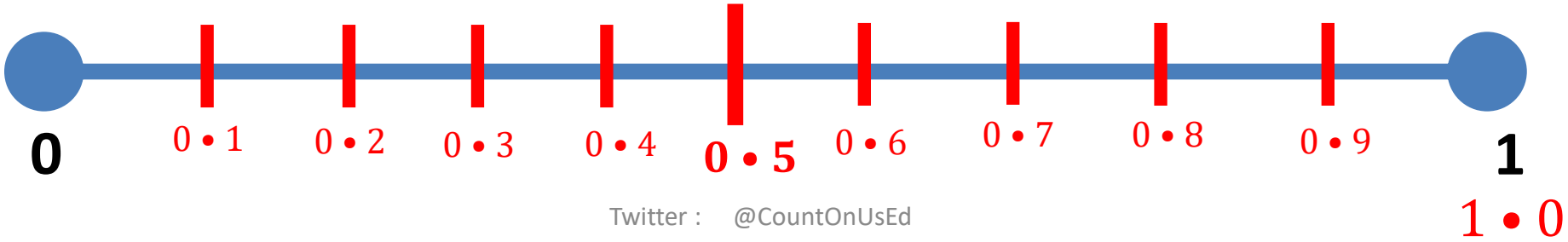

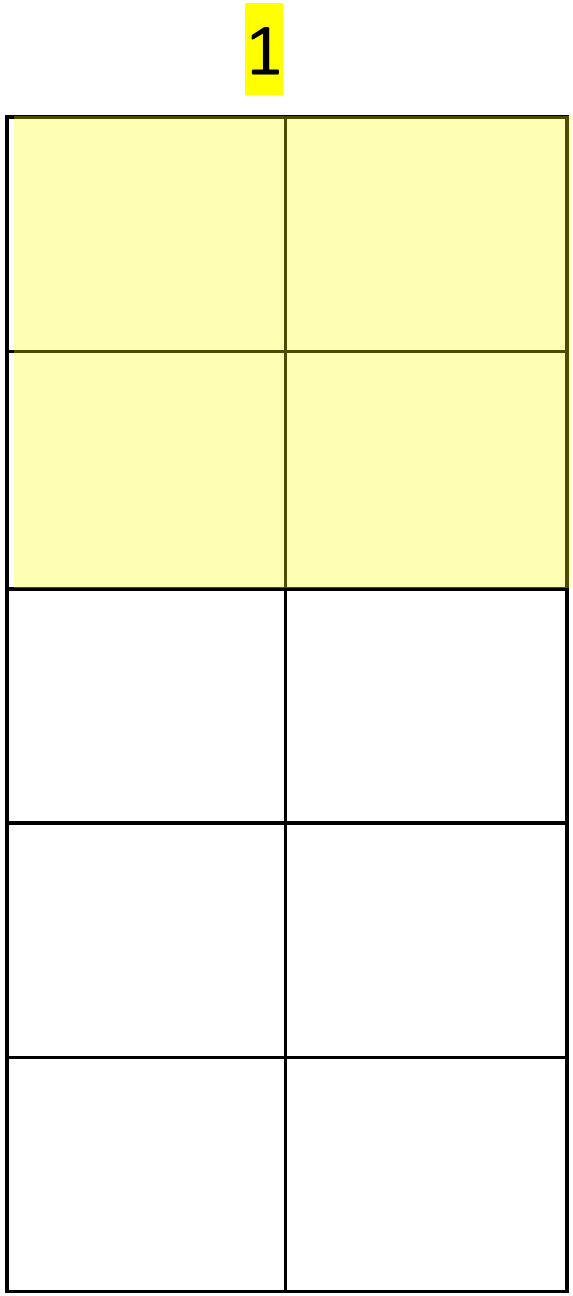

Ones	Tenths
0 •	4

$$\frac{4}{10} = \qquad 0 \bullet 4$$

CountOnUsEd

1

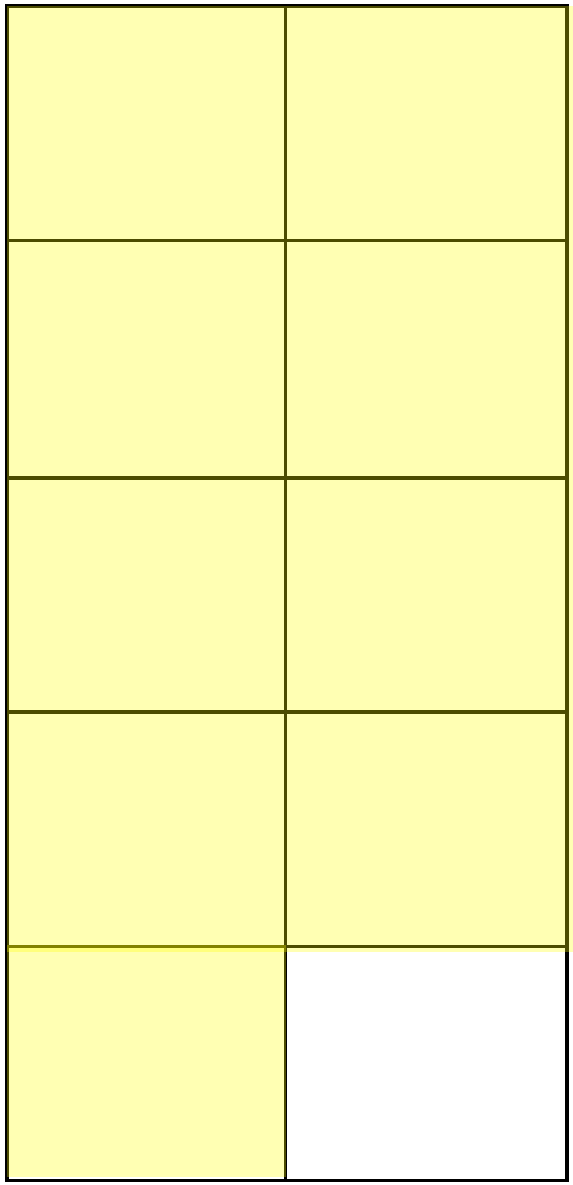

Ones		Tenths
0	•	9

$$\frac{9}{10} = 0 \bullet 9$$

CountOnUsEd

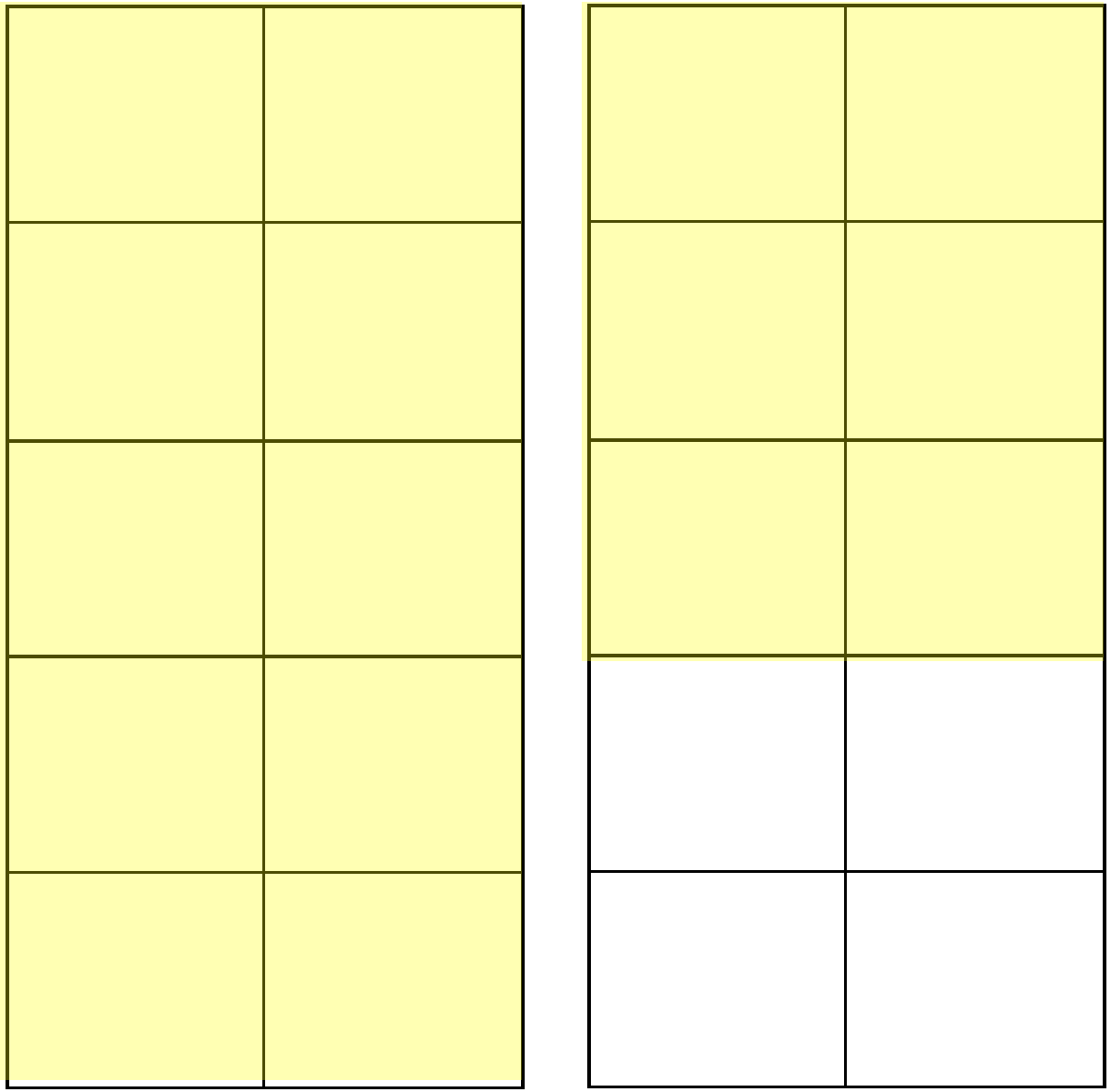

Ones	Tenths
1 •	6

$$1\frac{6}{10} = 1 \bullet 6$$

How many coloured blocks are there

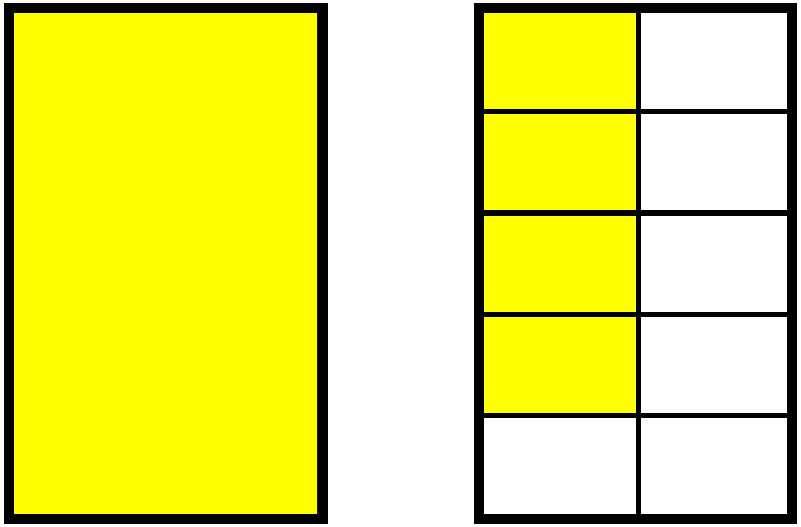

$$1\frac{4}{10} = 1 \bullet 4$$

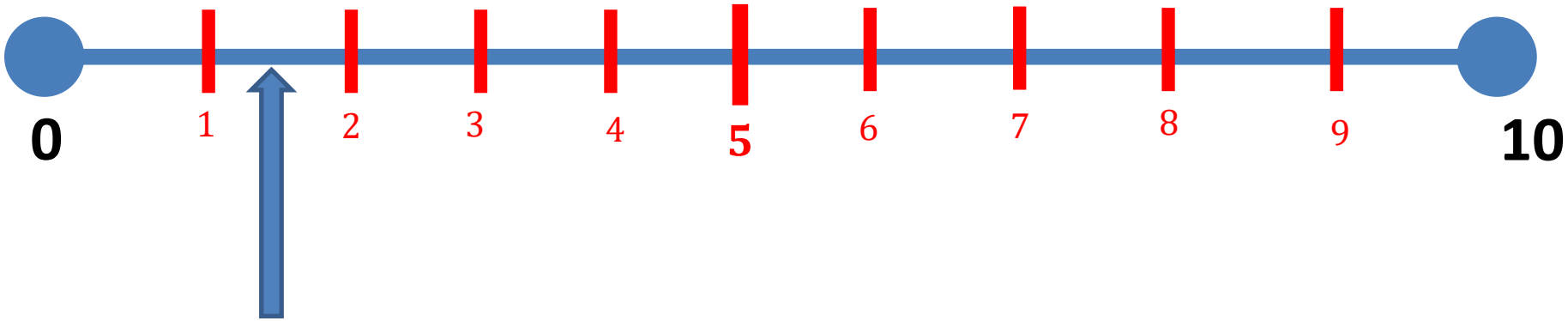

How many coloured blocks are there

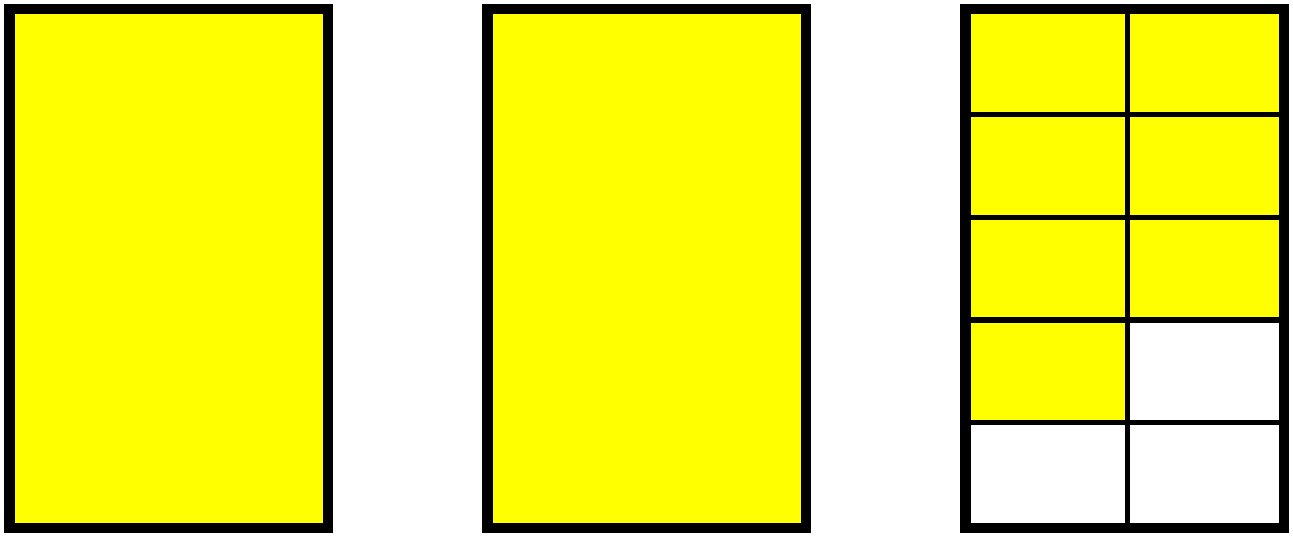

$$2\frac{7}{10}=2\bullet 7$$

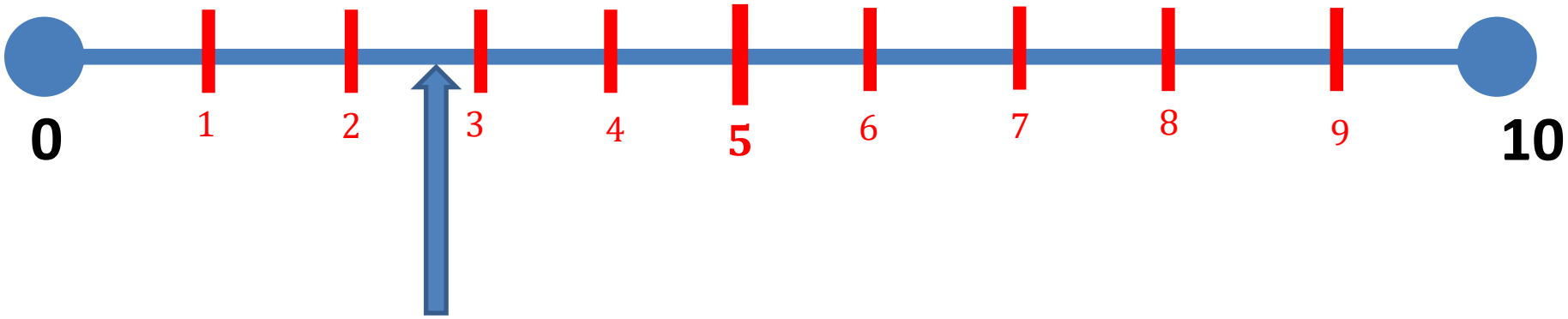

How many coloured blocks are there

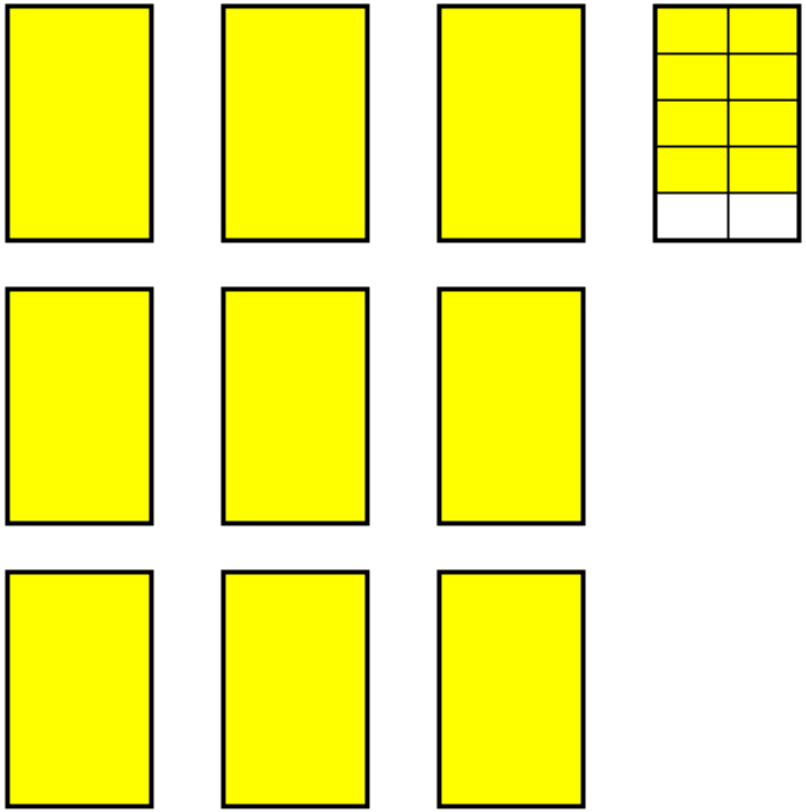

$$9\frac{8}{10}=9\bullet 8$$

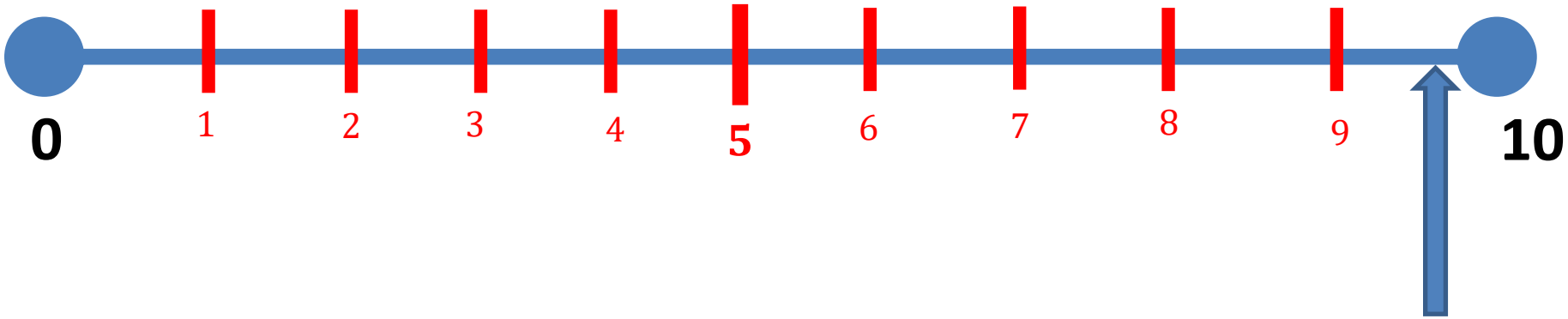

All slides and resources can be found at www.countonus.org.uk/learning-together

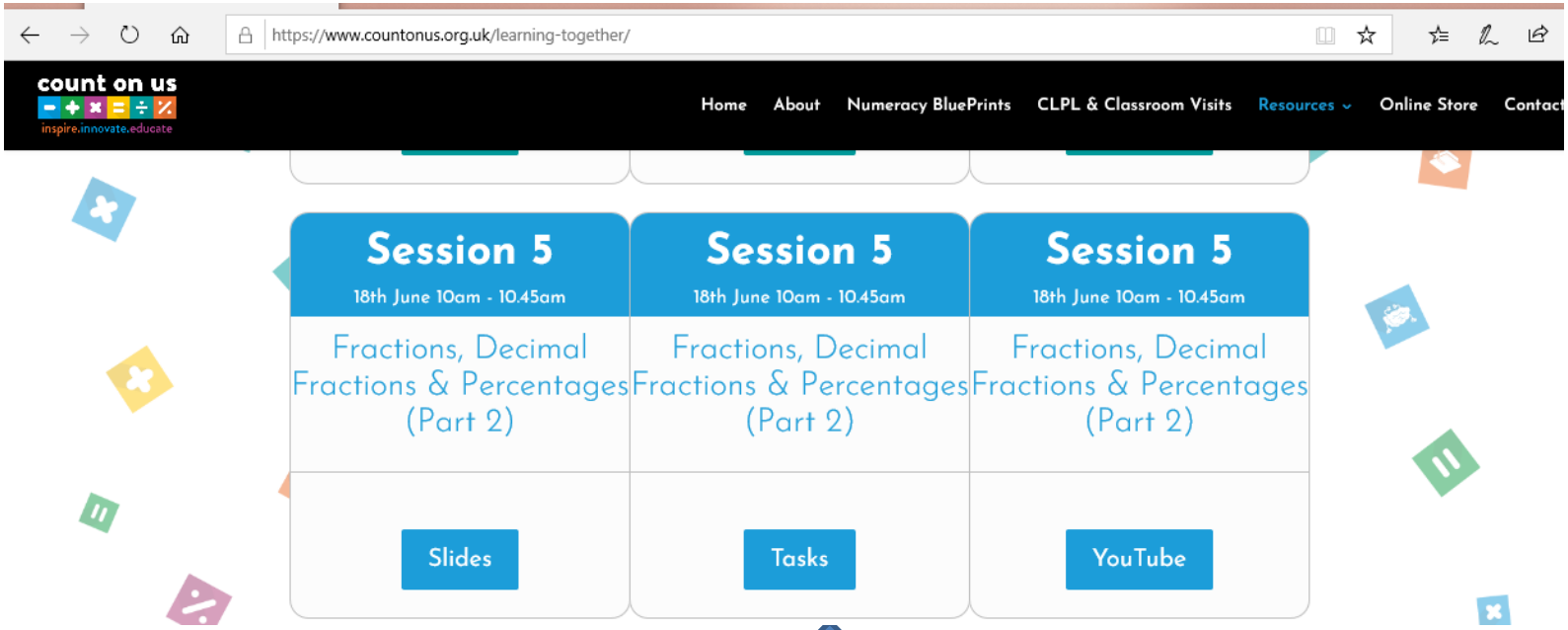

1

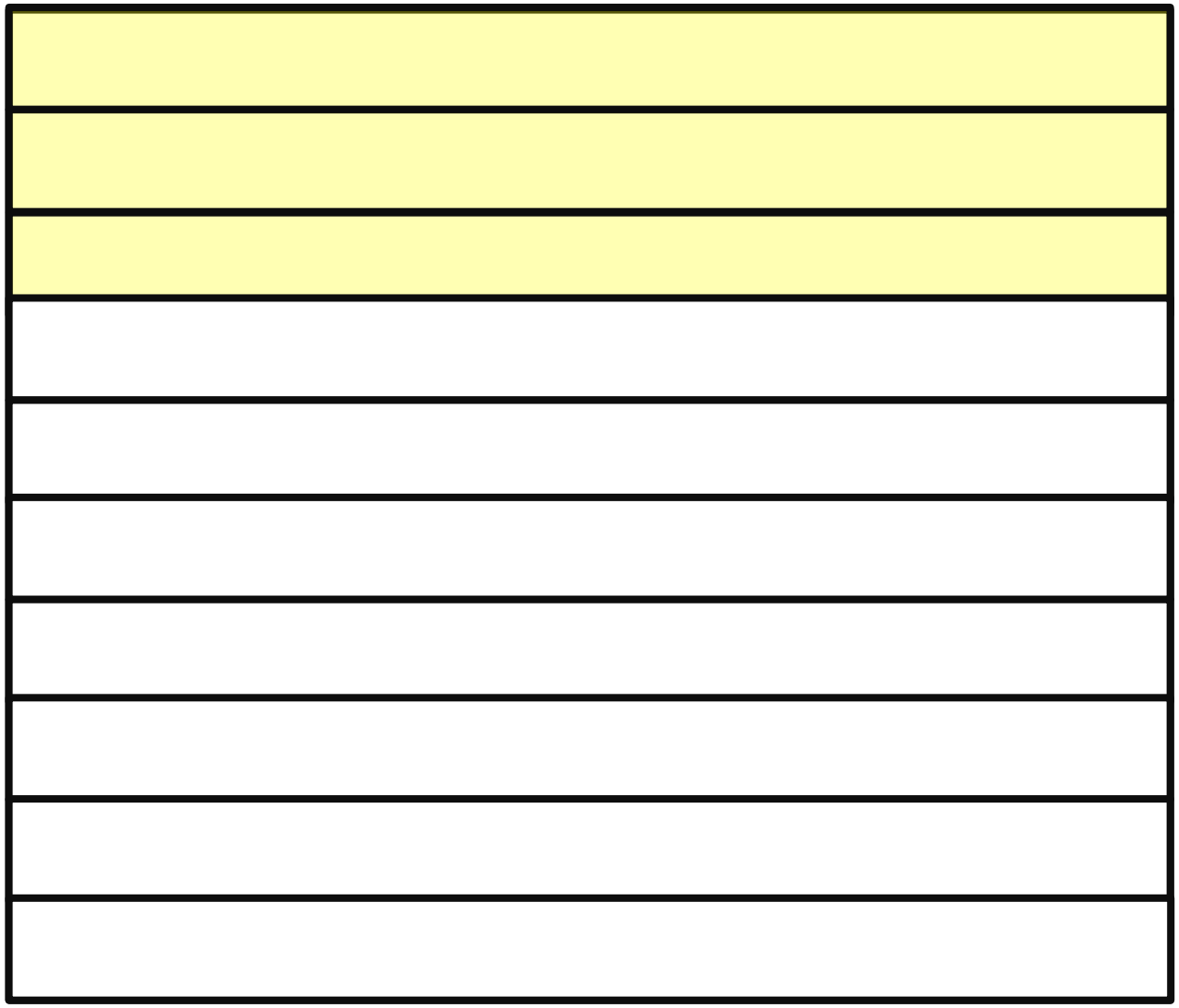

the shaded section = 0 • 3

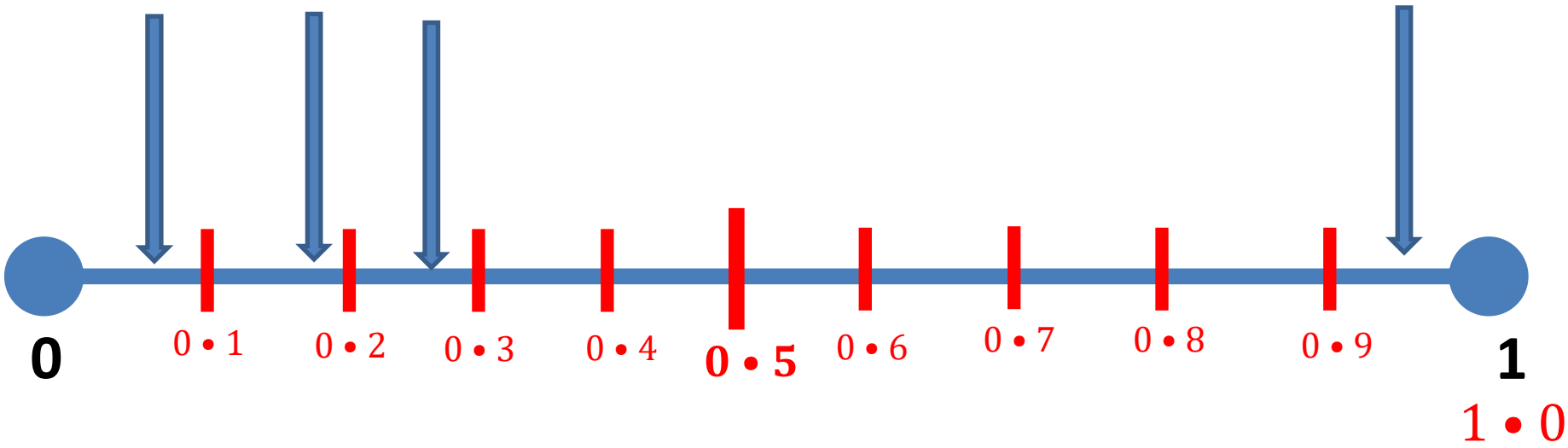

More decimal numbers exist in between

0 and 0•1

0•1 and 0• 2

0• 2 and 0• 3 …..etc

What does the shaded section represent here?

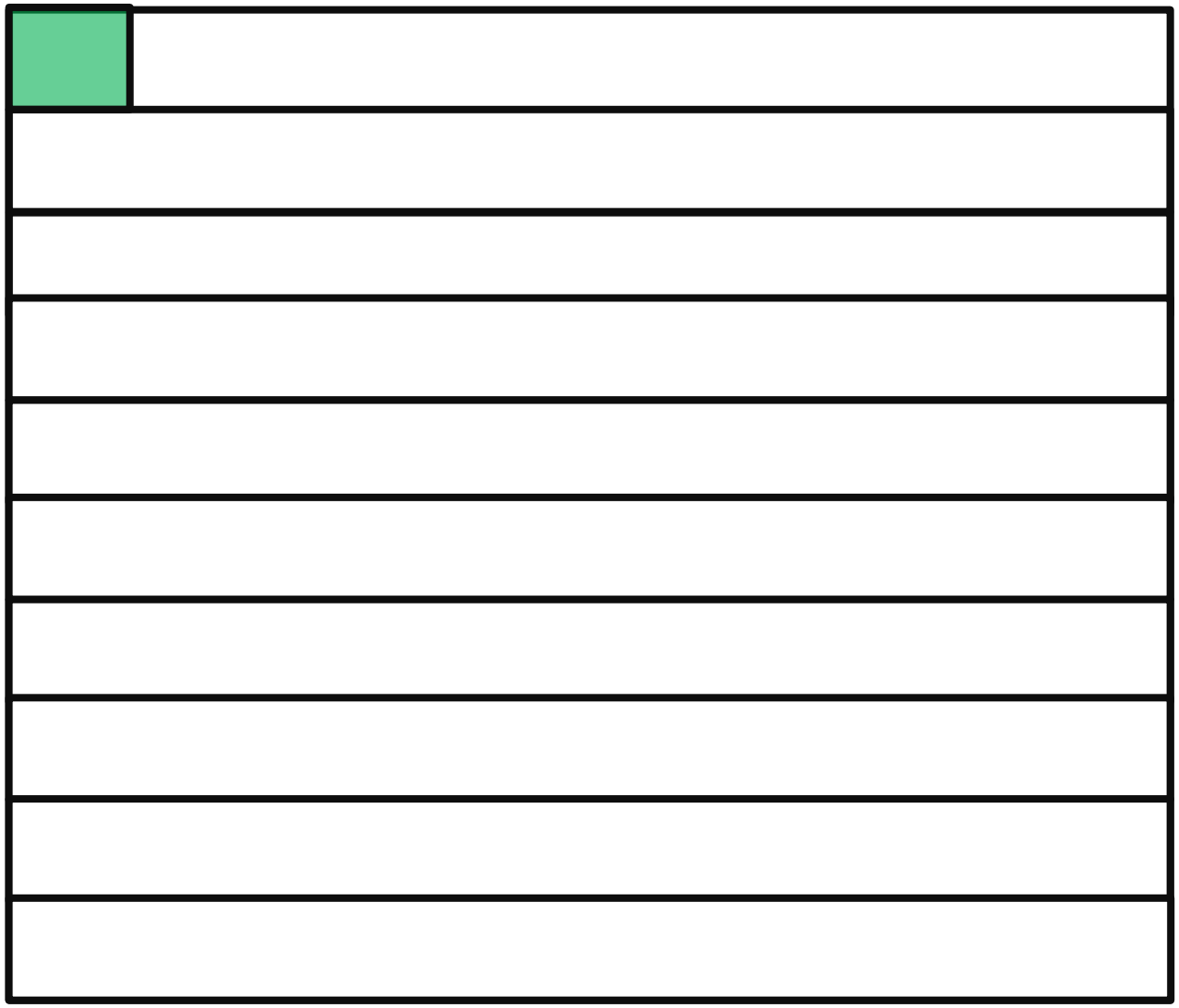

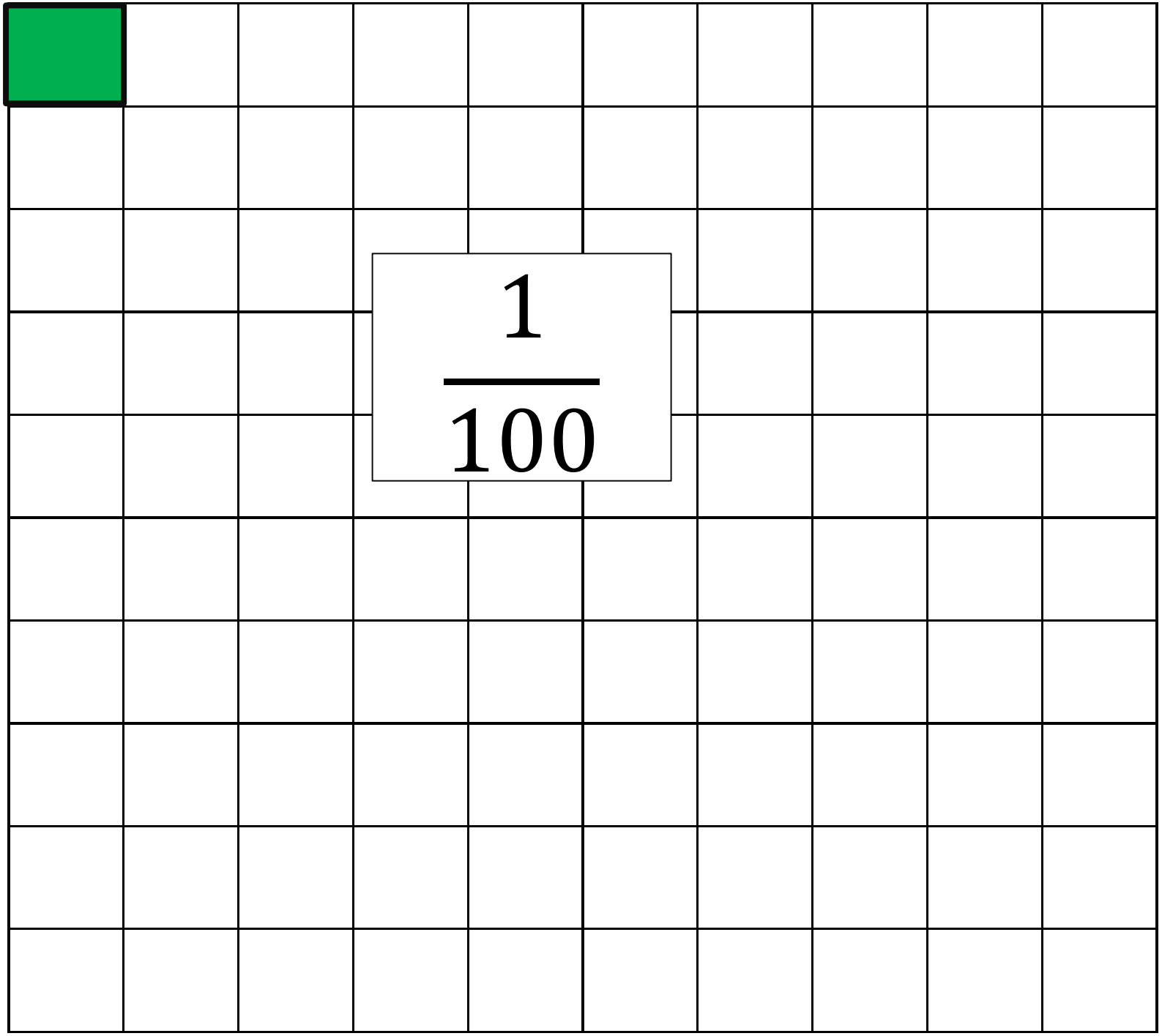
$\frac{1}{100}$

0.01

$$\frac{1}{100} = 0 \bullet 01$$

Ones		Tenths	Hundredths
0	•	0	1

Ones		Tenths	Hundredths
0	•	0	1

$$\frac{1}{100} = 0 \bullet 01$$

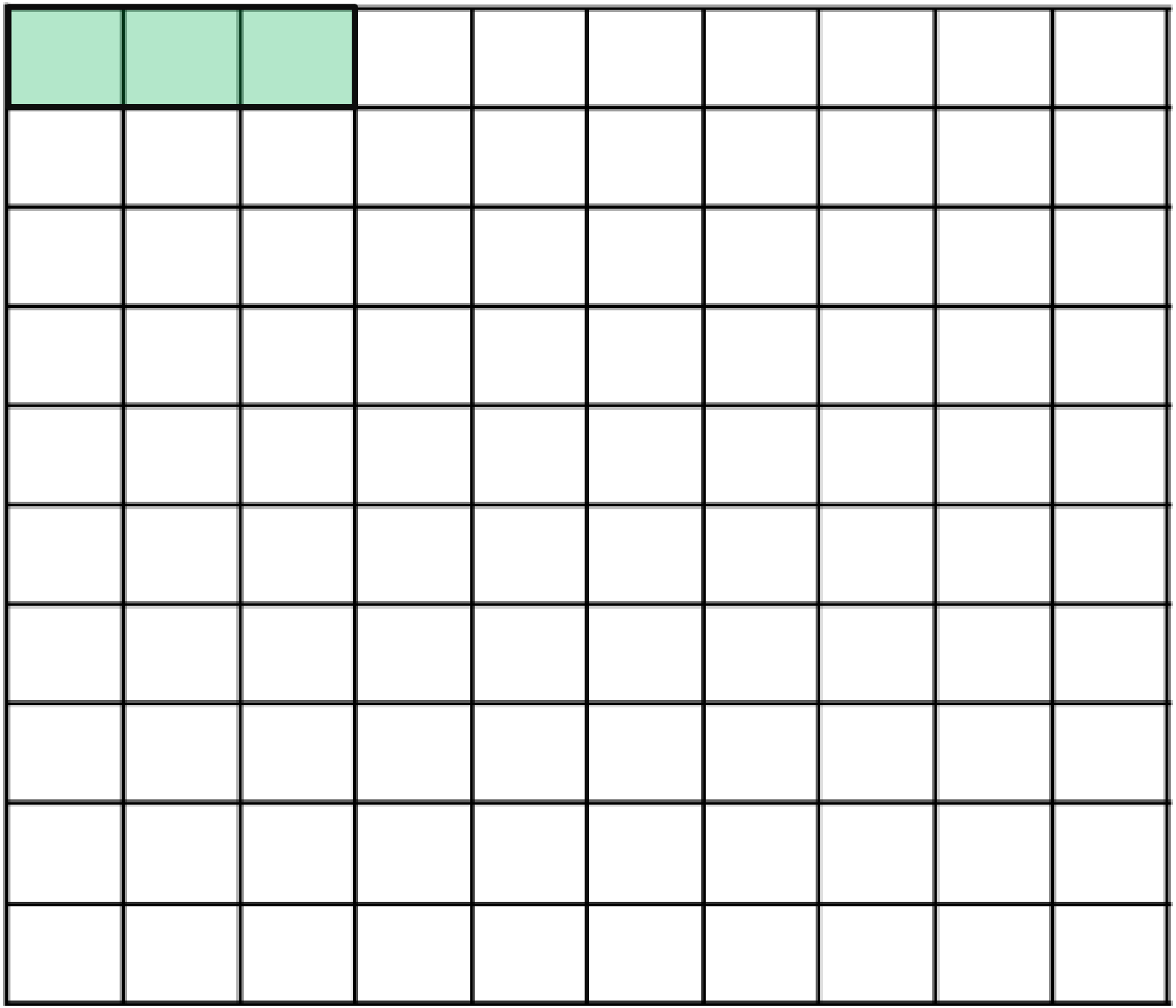

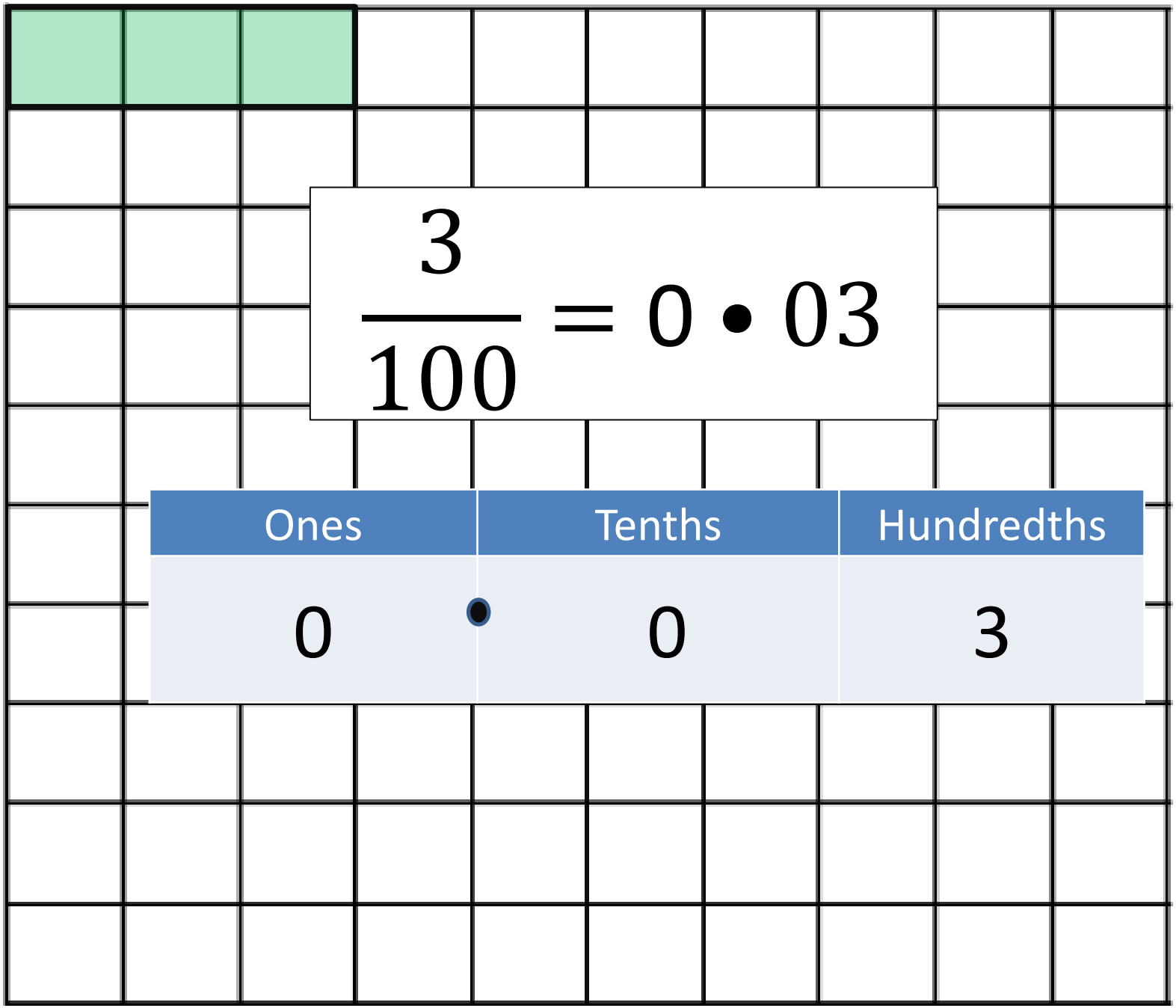

$$\frac{3}{100} = 0 \bullet 03$$

Ones	Tenths	Hundredths
0	0	3

Ones		Tenths	Hundredths
0	•	0	3

$$\frac{3}{100} = 0 \bullet 03$$

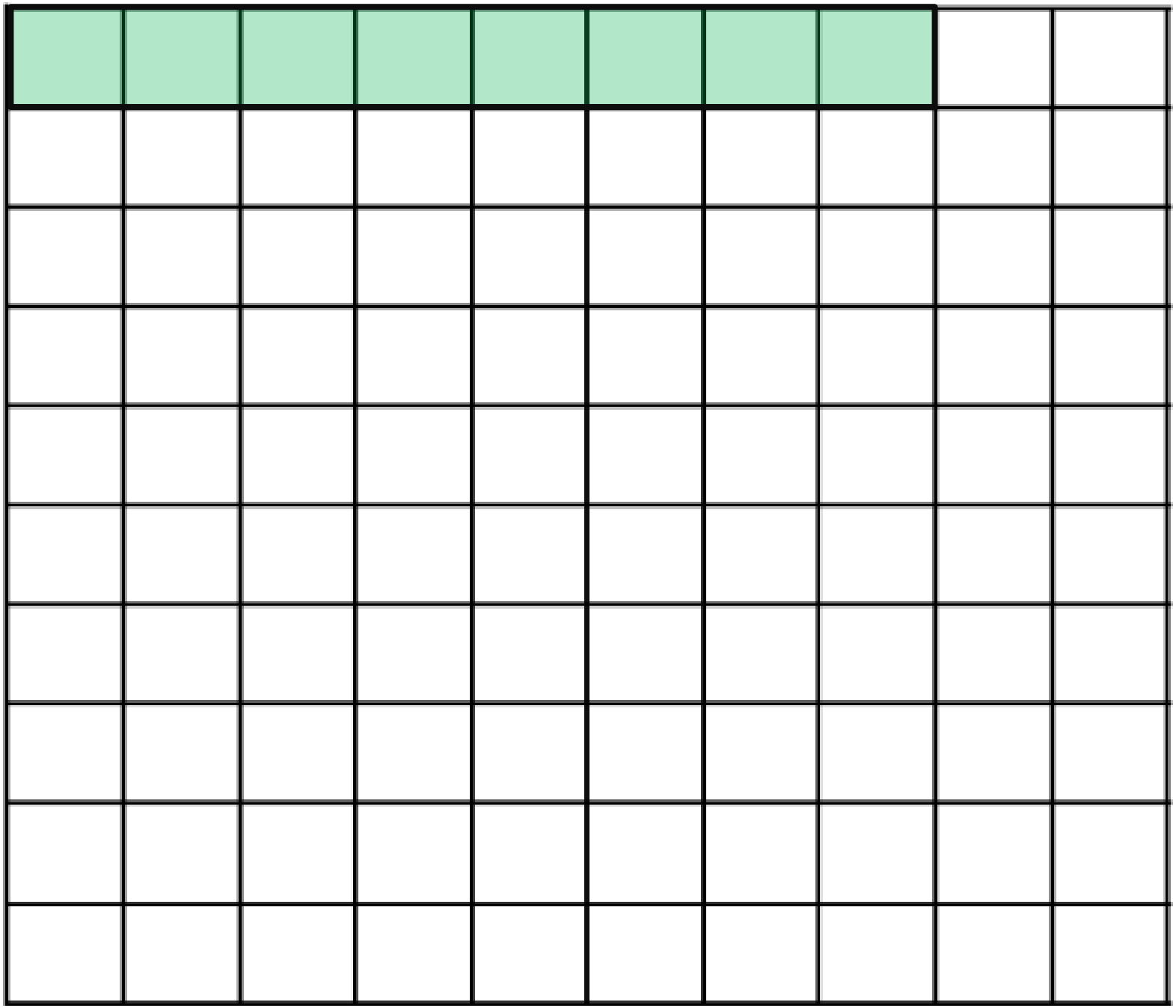

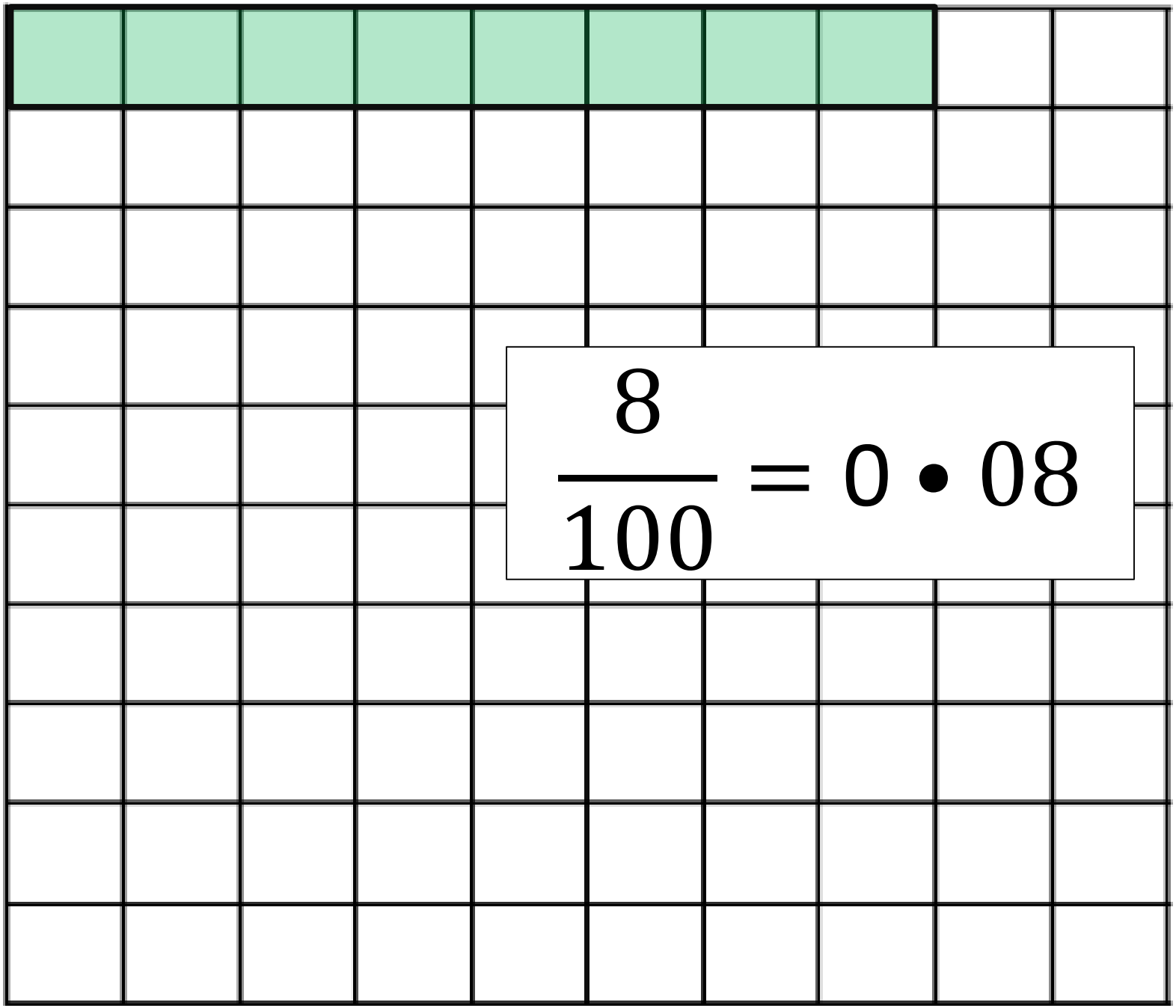

$$\frac{8}{100} = 0 \bullet 08$$

Ones		Tenths	Hundredths
0	•	0	8

$$\frac{8}{100} = 0 \bullet 08$$

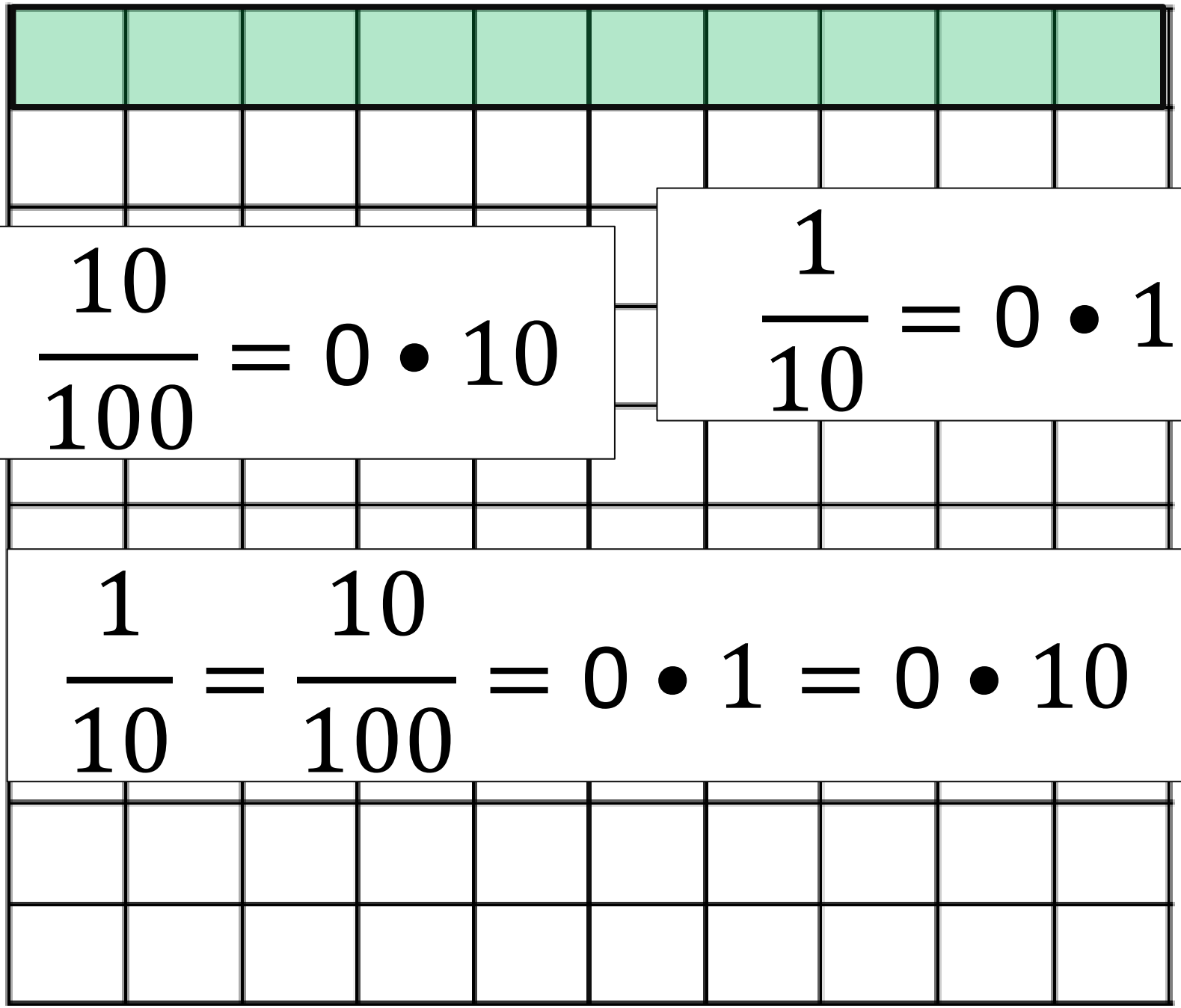

$$\frac{10}{100} = 0 \bullet 10$$

$$\frac{1}{10} = 0 \bullet 1$$

$$\frac{1}{10} = \frac{10}{100} = 0 \bullet 1 = 0 \bullet 10$$

Ones		Tenths	Hundredths
0	•	1	0

$$\frac{10}{100} = 0 \bullet 10$$

0.01	0.02	0.03	0.04	0.05	0.06	0.07	0.08	0.09	0.1

0.01	0.02	0.03	0.04	0.05	0.06	0.07	0.08	0.09	0.10

0.01	0.02	0.03	0.04	0.05	0.06	0.07	0.08	0.09	0.1
0.11	0.12	0.13	0.14	0.15	0.16	0.17	0.18	0.19	0.2
0.21	0.22	0.23	0.24	0.25	0.26	0.27	0.28	0.29	0.3
0.31	0.32	0.33	0.34	0.35	0.36	0.37	0.38	0.39	0.4
0.41	0.42	0.43	0.44	0.45	0.46	0.47	0.48	0.49	0.5
0.51	0.52	0.53	0.54	0.55	0.56	0.57	0.58	0.59	0.6
0.61	0.62	0.63	0.64	0.65	0.66	0.67	0.68	0.69	0.7
0.71	0.72	0.73	0.74	0.75	0.76	0.77	0.78	0.79	0.8
0.81	0.82	0.83	0.84	0.85	0.86	0.87	0.88	0.89	0.9
0.91	0.92	0.93	0.94	0.95	0.96	0.97	0.98	0.99	1

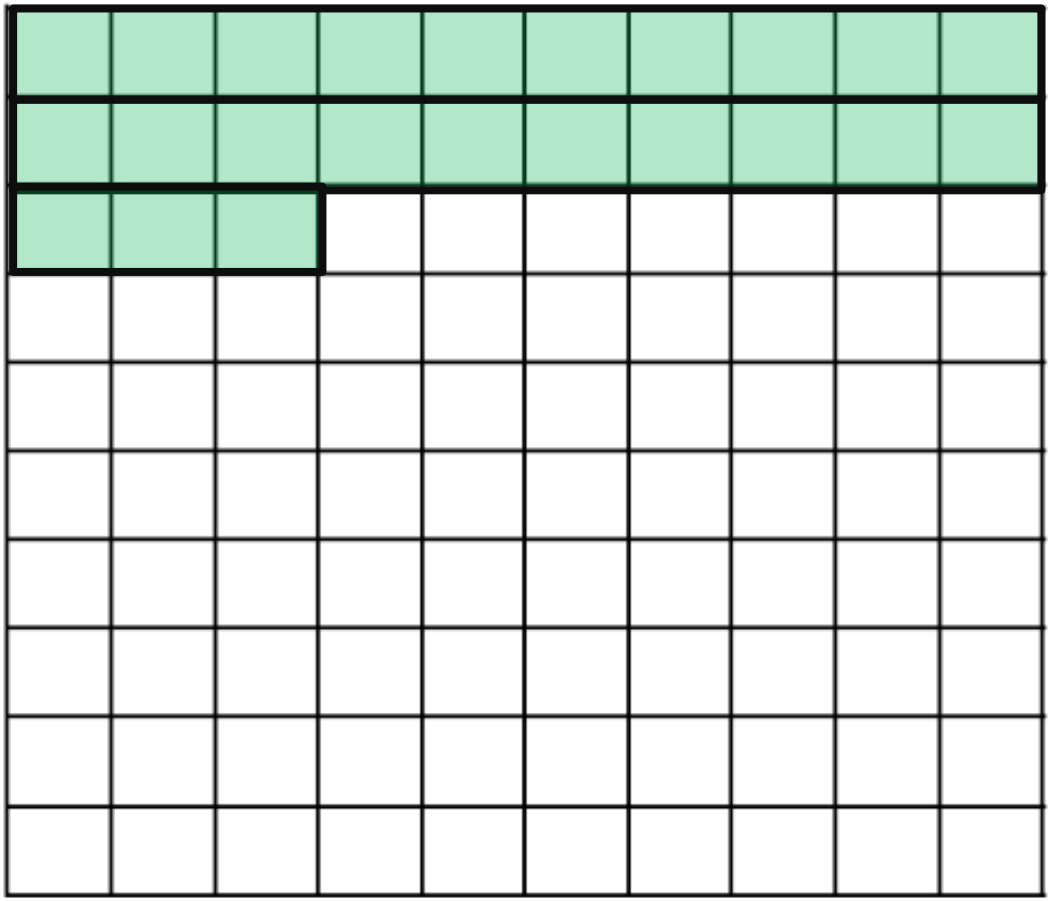

0.01	0.02	0.03	0.04	0.05	0.06	0.07	0.08	0.09	0.10
0.11	0.12	0.13	0.14	0.15	0.16	0.17	0.18	0.19	0.20
0.21	0.22	0.23	0.24	0.25	0.26	0.27	0.28	0.29	0.30
0.31	0.32	0.33	0.34	0.35	0.36	0.37	0.38	0.39	0.40
0.41	0.42	0.43	0.44	0.45	0.46	0.47	0.48	0.49	0.50
0.51	0.52	0.53	0.54	0.55	0.56	0.57	0.58	0.59	0.60
0.61	0.62	0.63	0.64	0.65	0.66	0.67	0.68	0.69	0.70
0.71	0.72	0.73	0.74	0.75	0.76	0.77	0.78	0.79	0.80
0.81	0.82	0.83	0.84	0.85	0.86	0.87	0.88	0.89	0.90
0.91	0.92	0.93	0.94	0.95	0.96	0.97	0.98	0.99	1.00

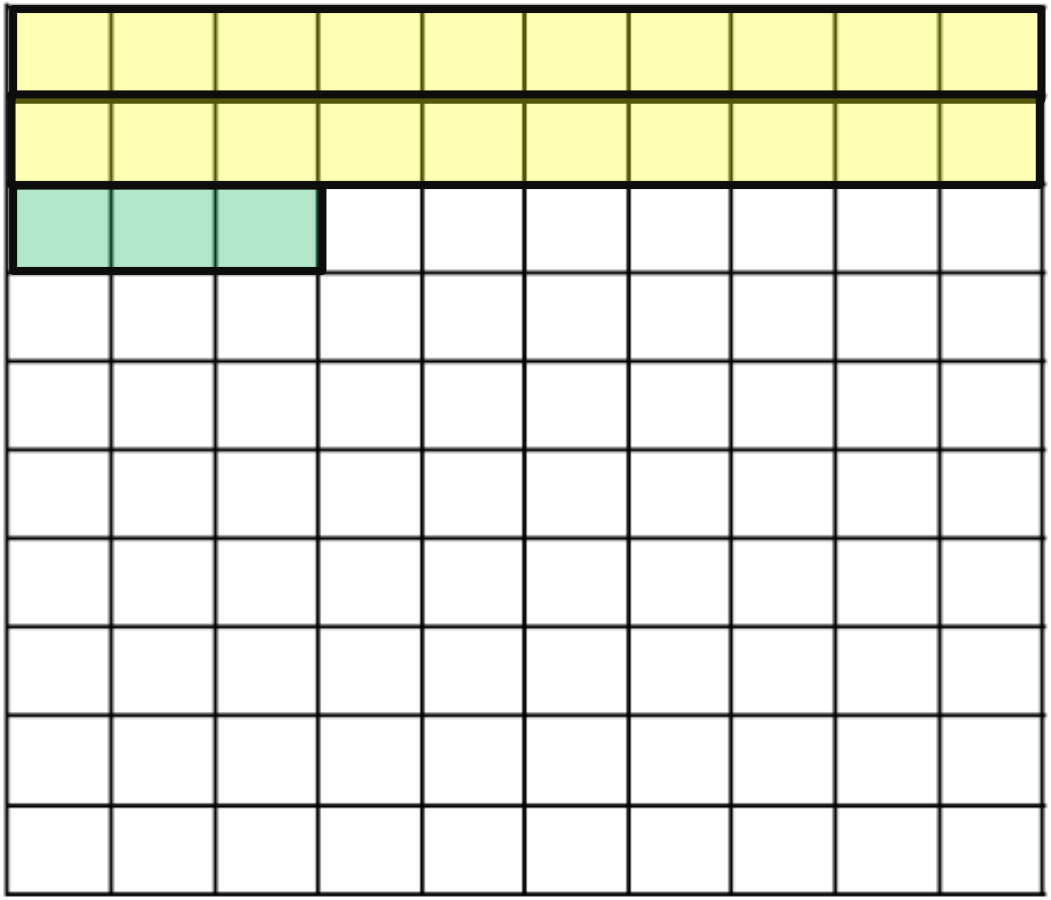

$$\frac{23}{100} = 0 \bullet 23$$

Ones		Tenths	Hundredths
0	•	2	3

$$\frac{2}{10} = 0 \bullet 2$$

$$\frac{3}{100} = 0 \bullet 03$$

$$0 \bullet 2\mathbf{0} + 0 \bullet 03$$

$$= 0 \bullet 23$$

Ones		Tenths	Hundredths
0	•	2	3

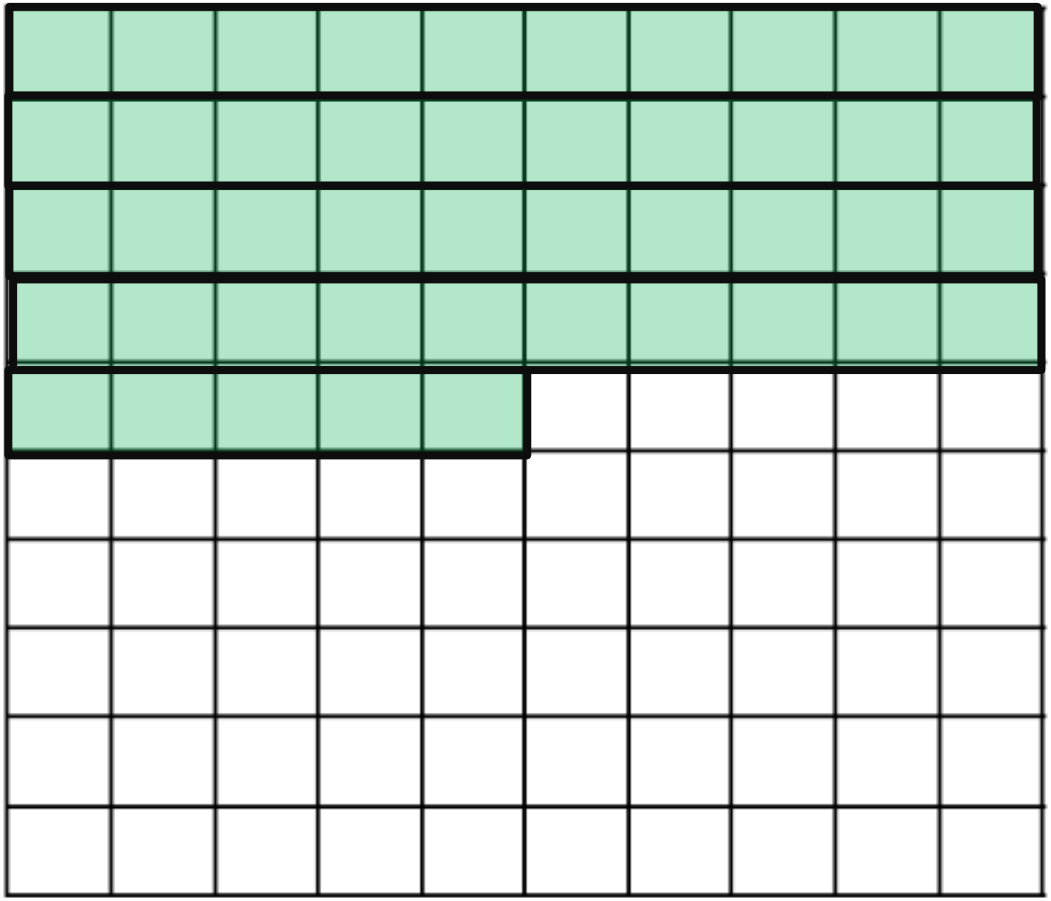

$$\frac{45}{100}$$

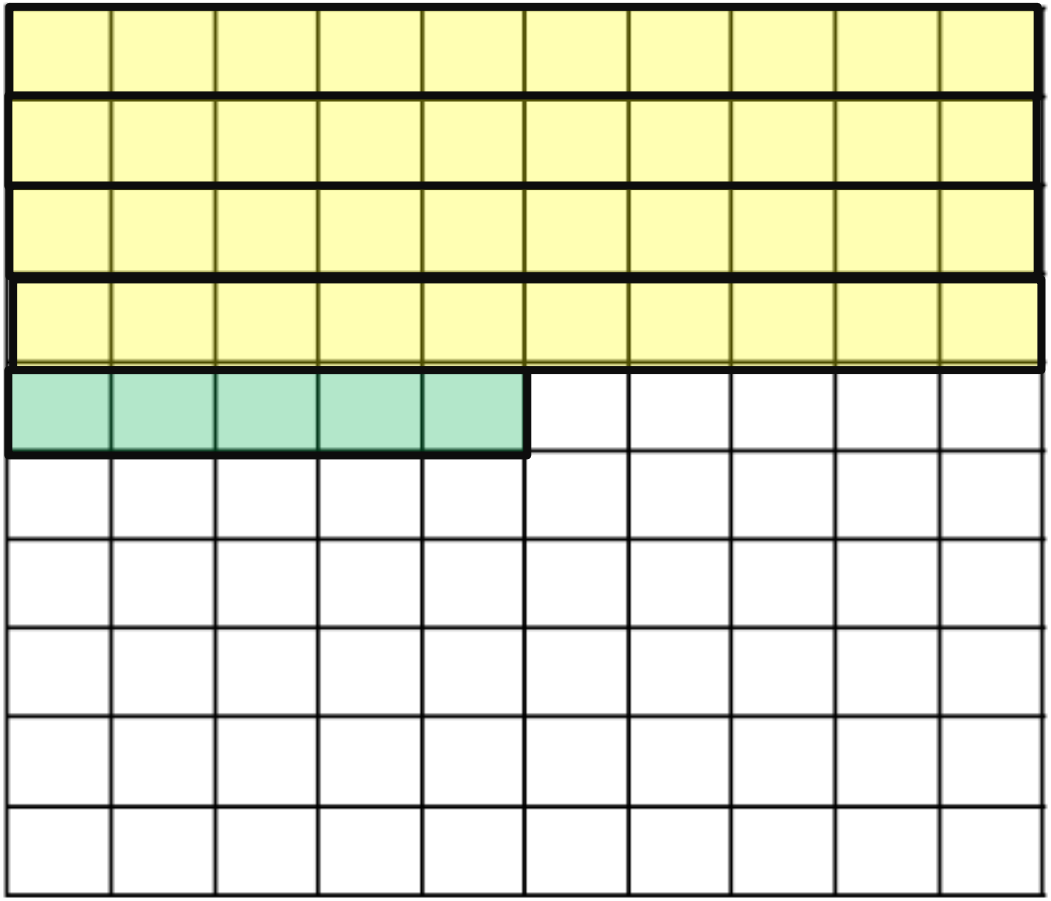

$$\frac{4}{10}$$

$$\frac{5}{100}$$

Ones		Tenths	Hundredths
0	.	4	5

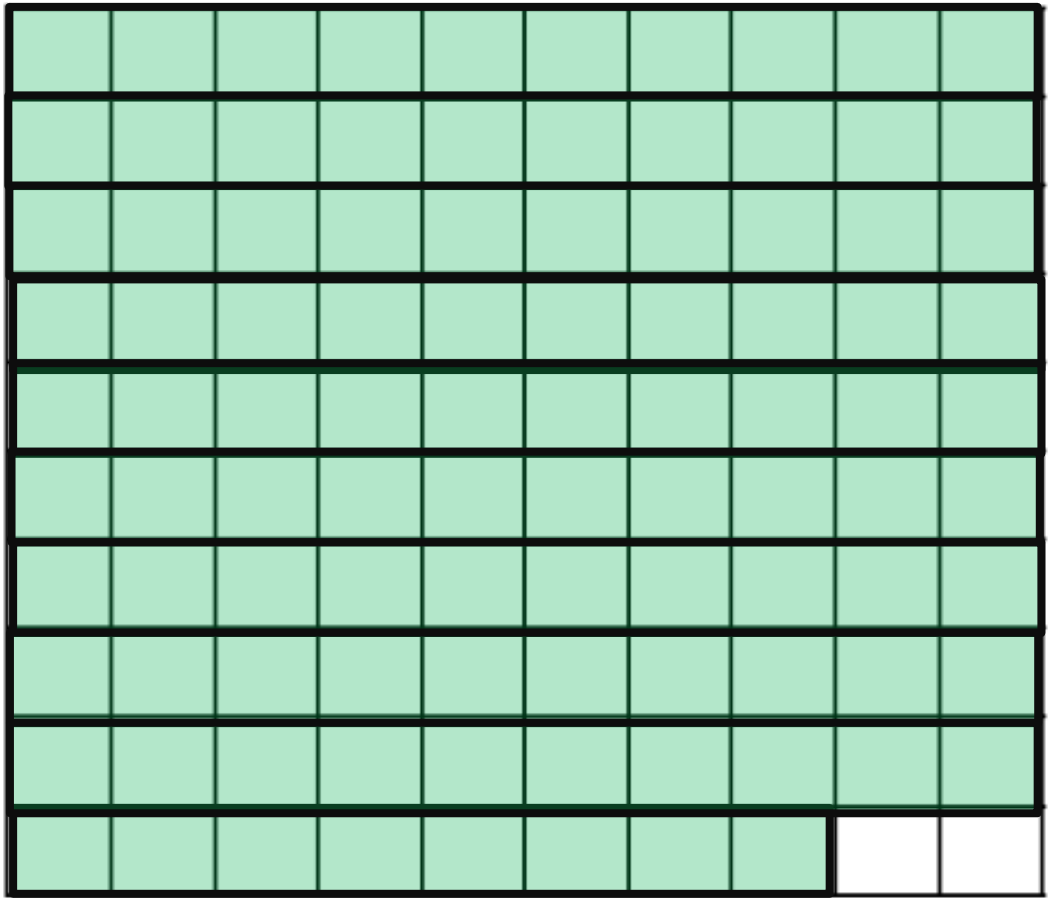

$$\frac{98}{100}$$

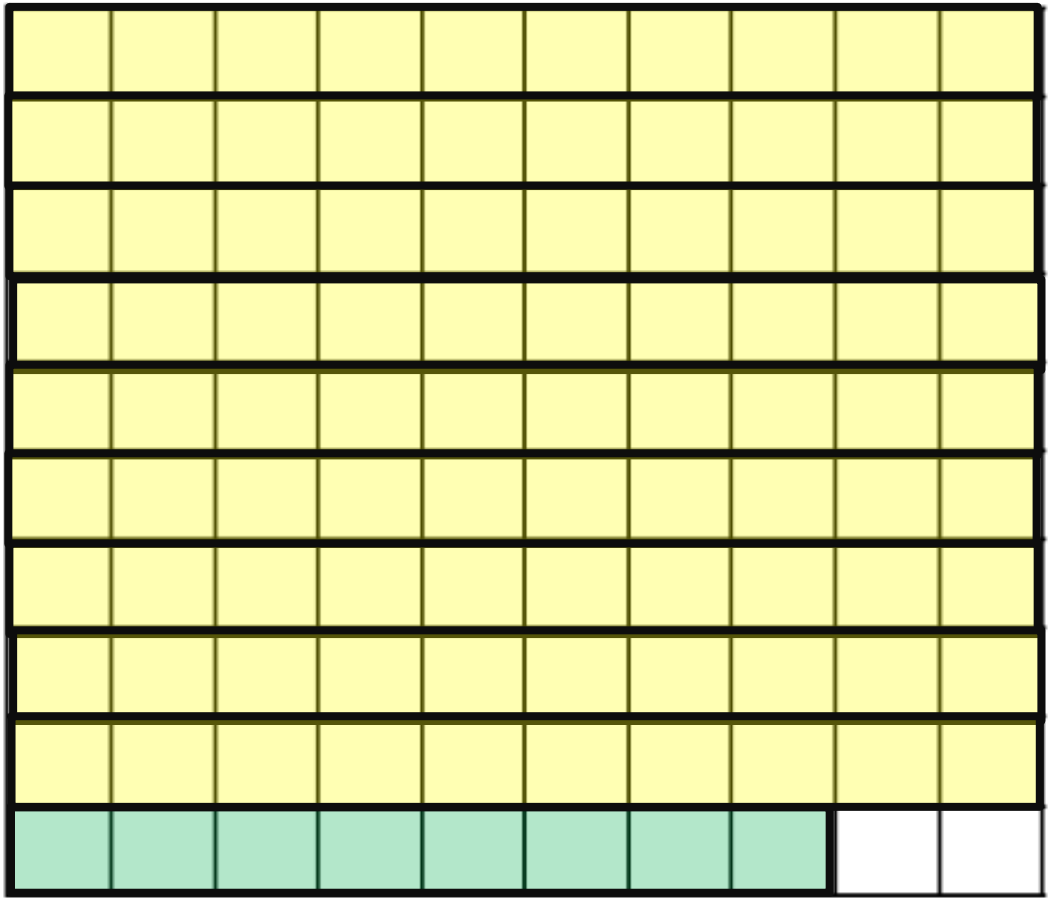

$$\frac{9}{10}$$

$$\frac{8}{100}$$

Ones		Tenths	Hundredths
0	.	9	8

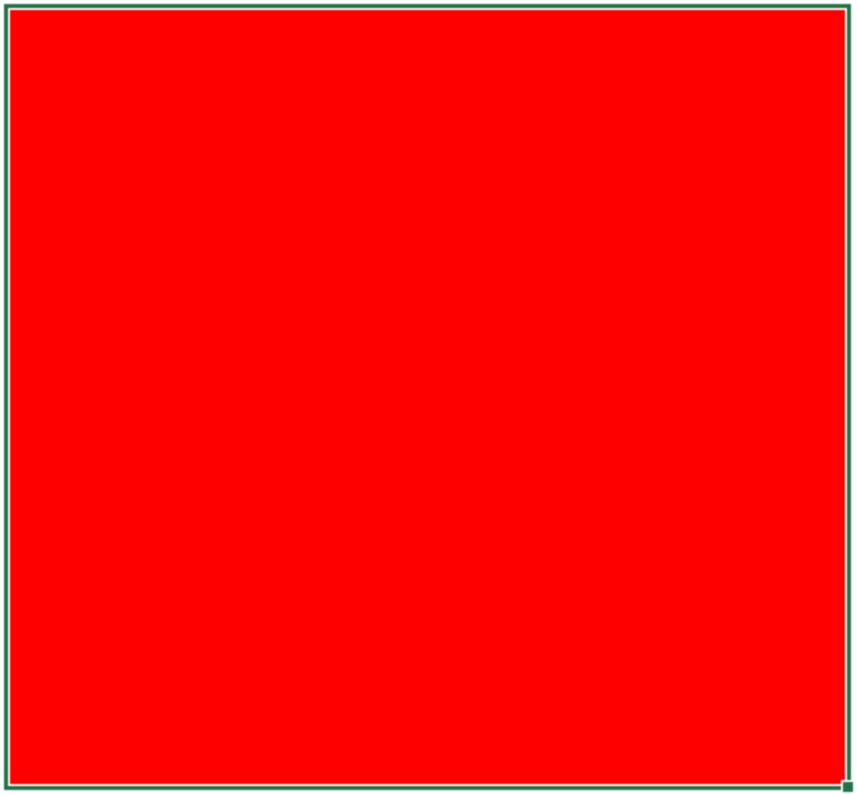

1

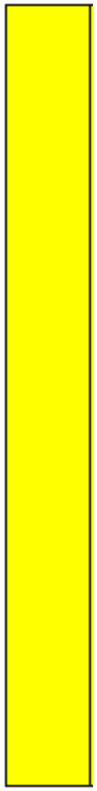

$\frac{1}{10}$

$= 0 \bullet 1$

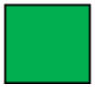

$\frac{1}{100}$

$= 0 \bullet 01$

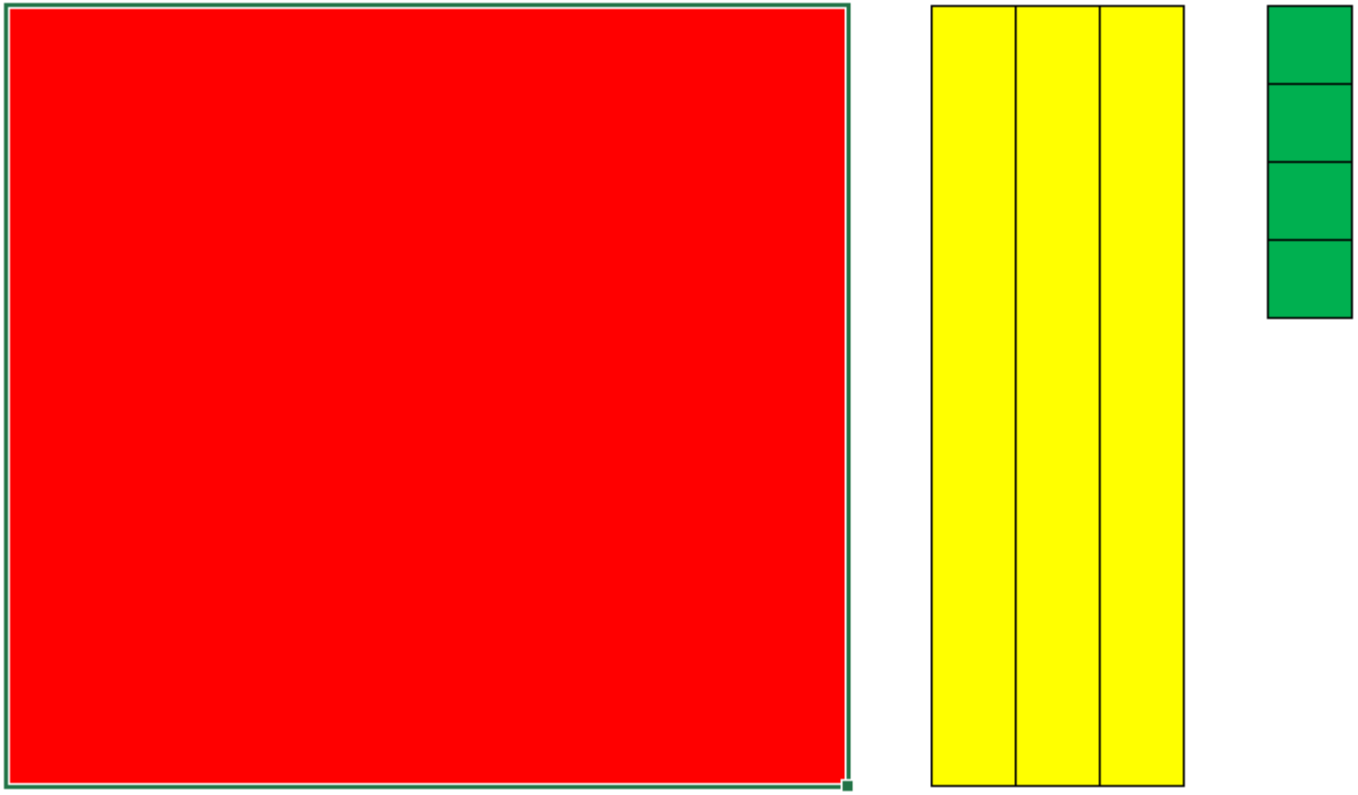

Ones	Tenths	Hundredths
1 .	3	4

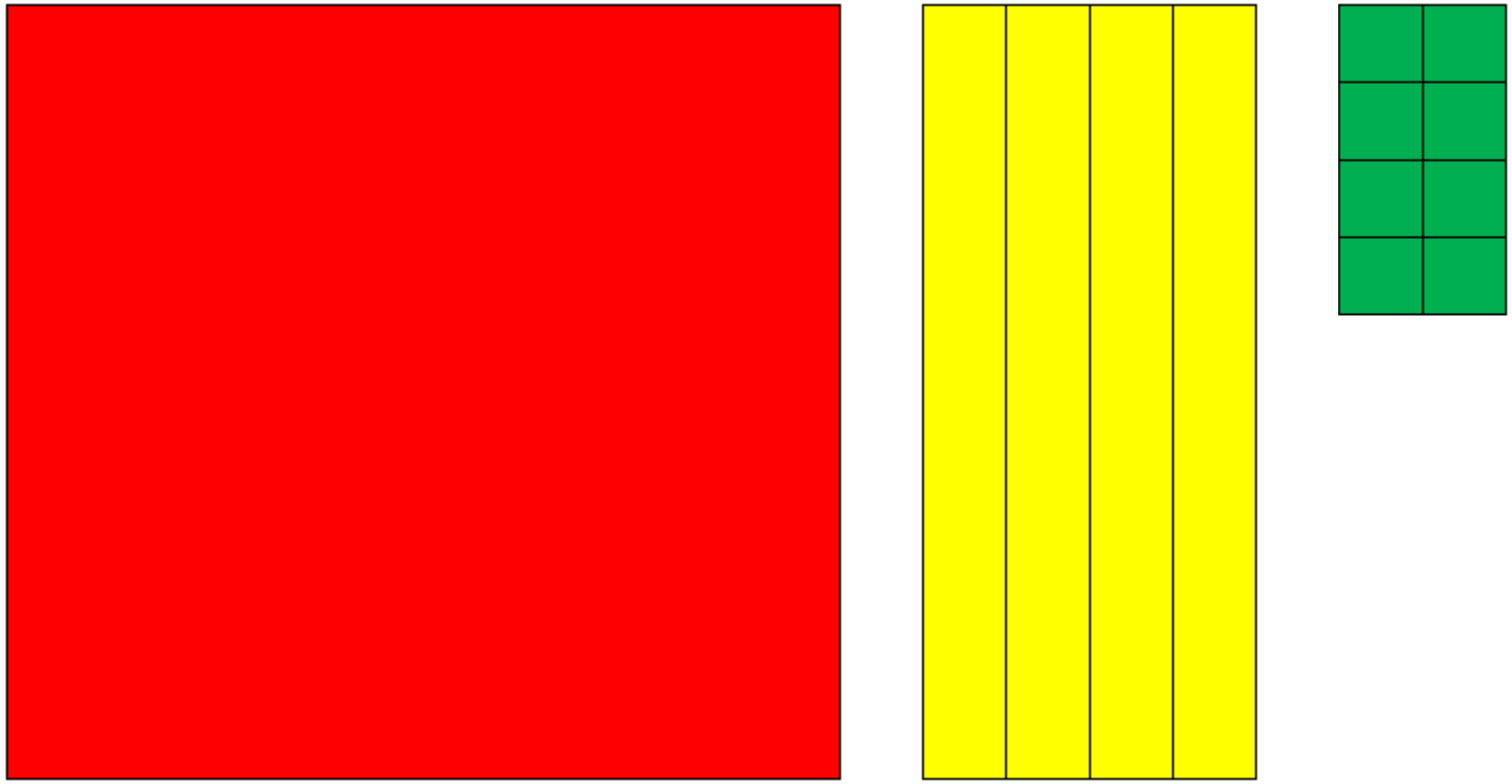

Ones		Tenths	Hundredths
1	•	4	8

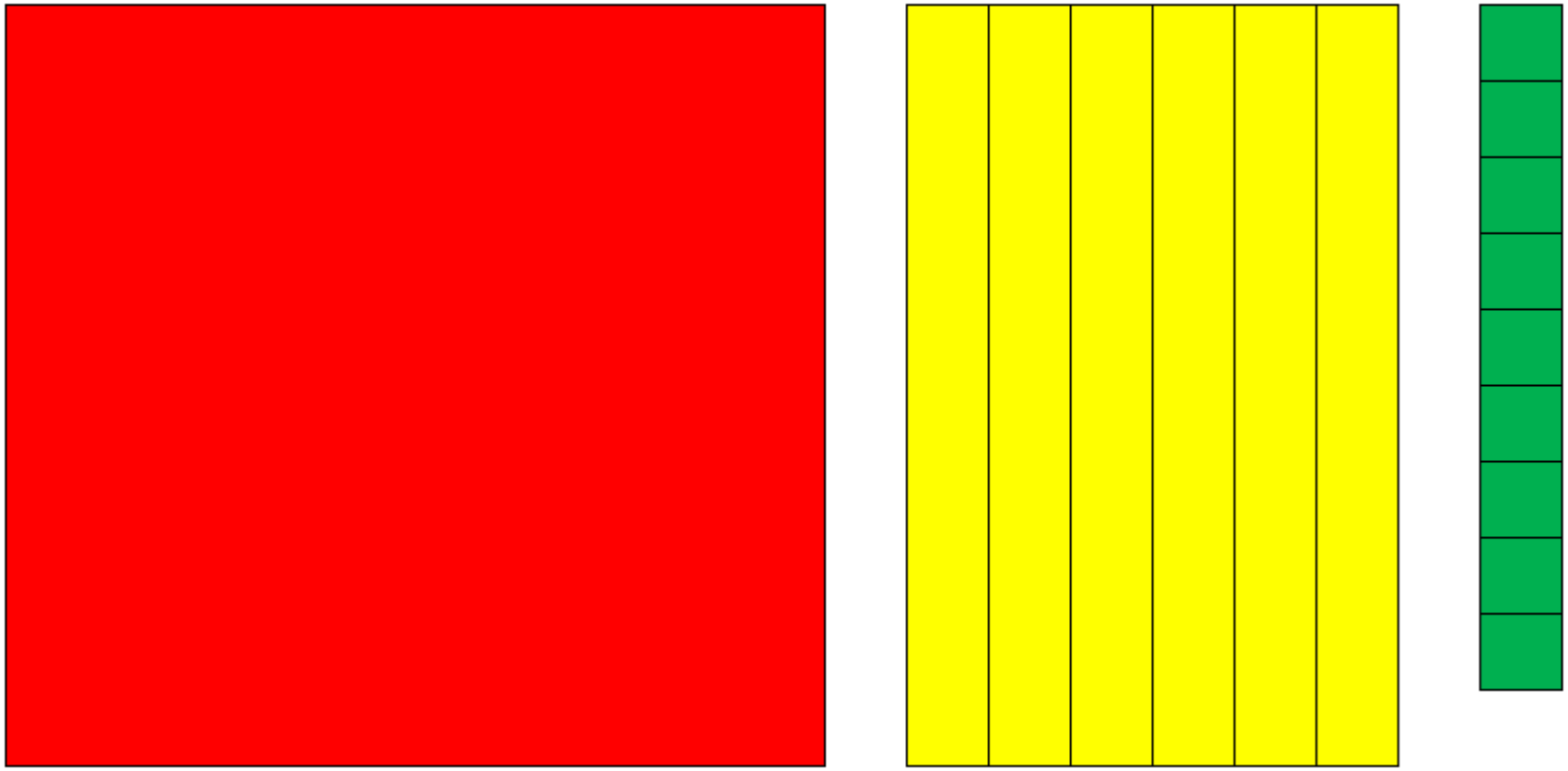

Ones		Tenths	Hundredths
1	•	6	9

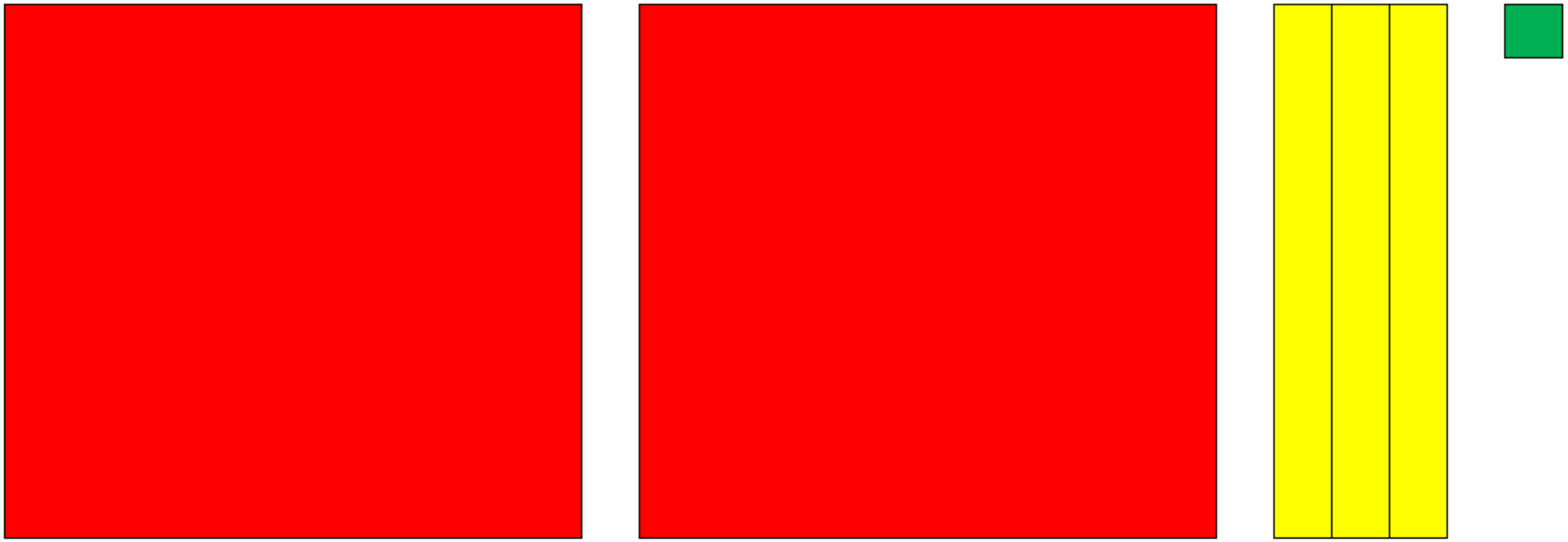

Ones	Tenths	Hundredths
2 .	3	1

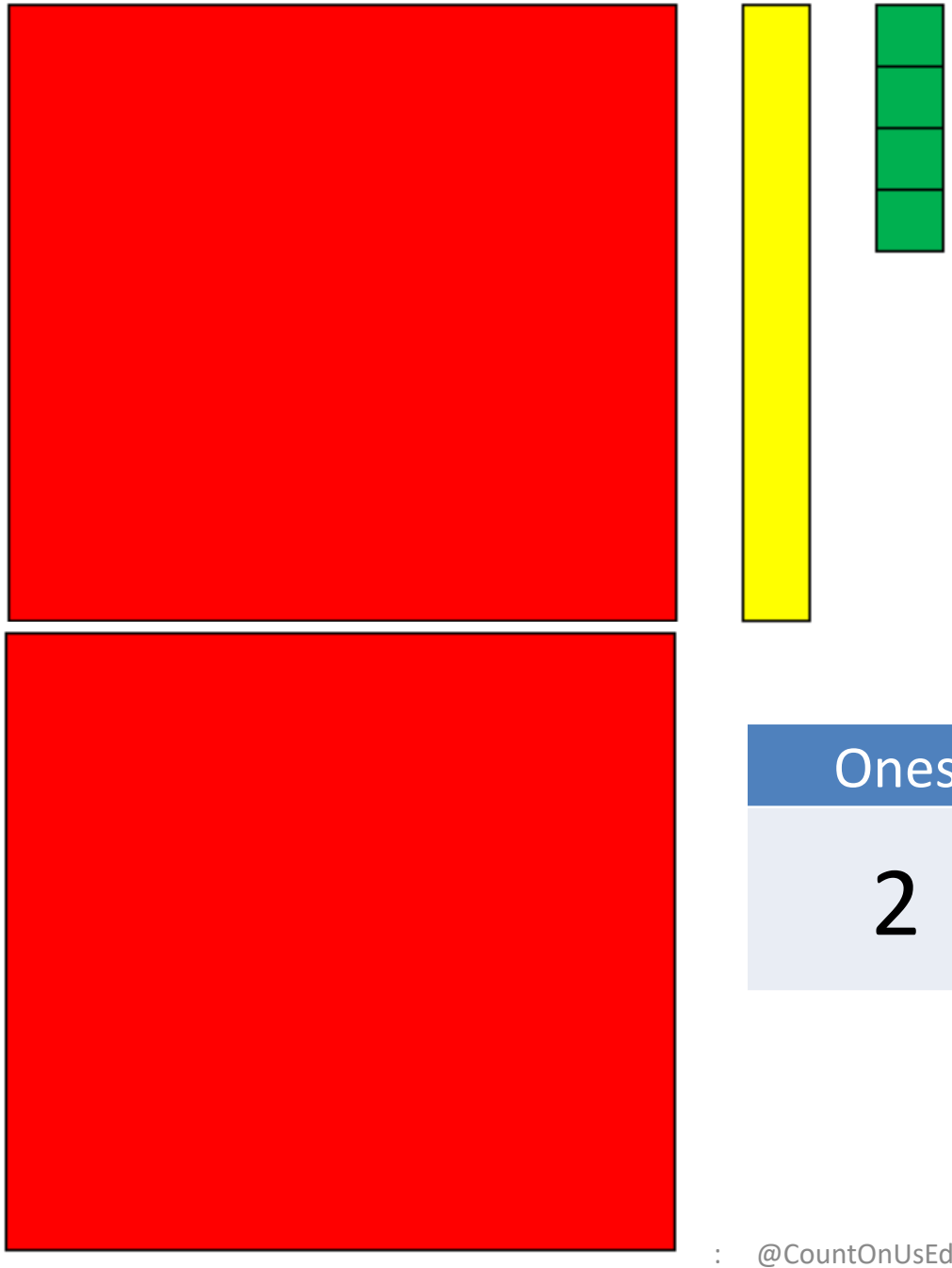

Ones	Tenths	Hundredths
2	1	4

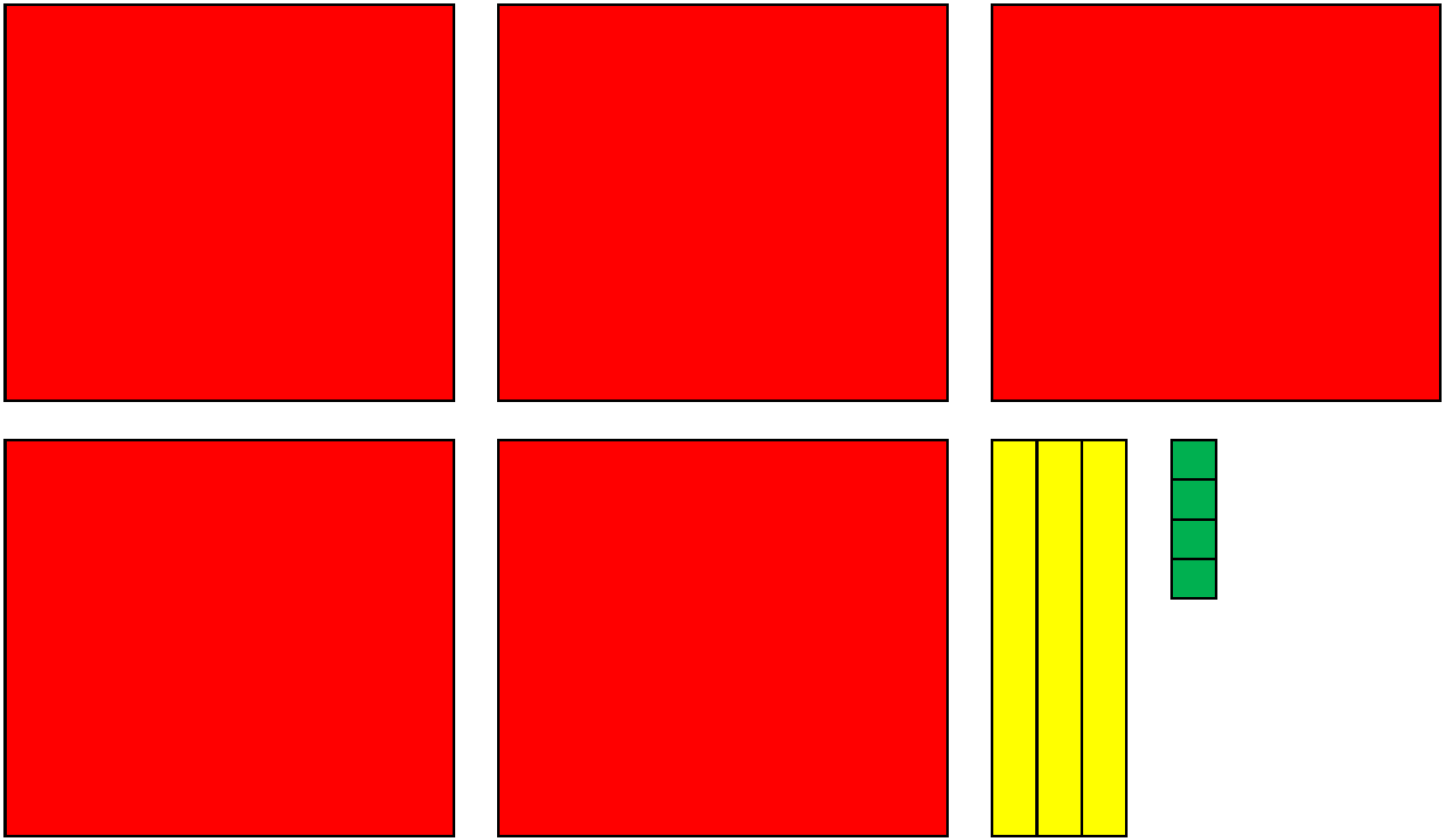

Ones	Tenths	Hundredths
5	3	4

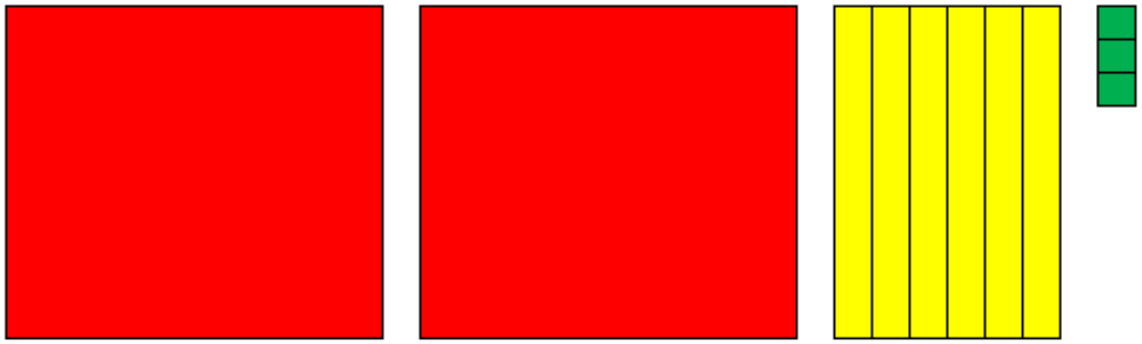

Ones	Tenths	Hundredths
2	6	3

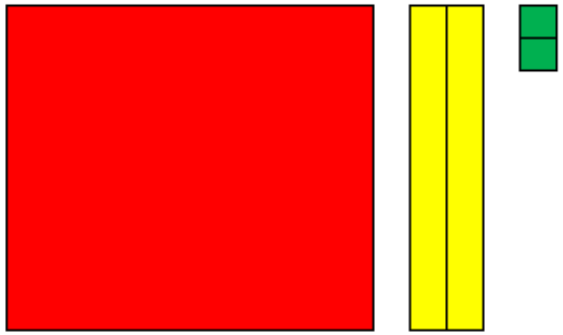

Ones	Tenths	Hundredths
1	2	2

TOTAL =

Ones	Tenths	Hundredths
3	8	5

Ordering decimals

Put these decimals in order of size smallest to biggest

$0 \bullet 17$ $0 \bullet 3$ $0 \bullet 33$

$0 \bullet 2$ $0 \bullet 03$

When ordering decimals it is helpful to have all the decimals with the same number of decimal places (pad with zeros to help)

Ordering decimals

Put these decimals in order of size smallest to biggest

$0 \bullet 17$ $0 \bullet 3\mathbf{0}$ $0 \bullet 33$

$0 \bullet 2\mathbf{0}$ $0 \bullet 03$

When ordering decimals it is helpful to have all the decimals with the same number of decimal places (pad with zeros to help)

$0 \bullet 03$ $0 \bullet 17$ $0 \bullet 2\mathbf{0}$ $0 \bullet 3\mathbf{0}$ $0 \bullet 33$

Ordering decimals

Put these decimals in order of size smallest to biggest

$0 \bullet 7$ $0 \bullet 79$ $0 \bullet 007$

$0 \bullet 17$ $0 \bullet 07$

When ordering decimals it is helpful to have all the decimals with the same number of decimal places (pad with zeros to help)

Ordering decimals

Put these decimals in order of size smallest to biggest

$0 \bullet 7\mathbf{00}$ $0 \bullet 79\mathbf{0}$ $0 \bullet 007$

$0 \bullet 17\mathbf{0}$ $0 \bullet 07\mathbf{0}$

When ordering decimals it is helpful to have all the decimals with the same number of decimal places (pad with zeros to help)

$0 \bullet 007$ $0 \bullet 07\mathbf{0}$ $0 \bullet 17\mathbf{0}$ $0 \bullet 7\mathbf{00}$ $0 \bullet 79\mathbf{0}$

Adding Decimals

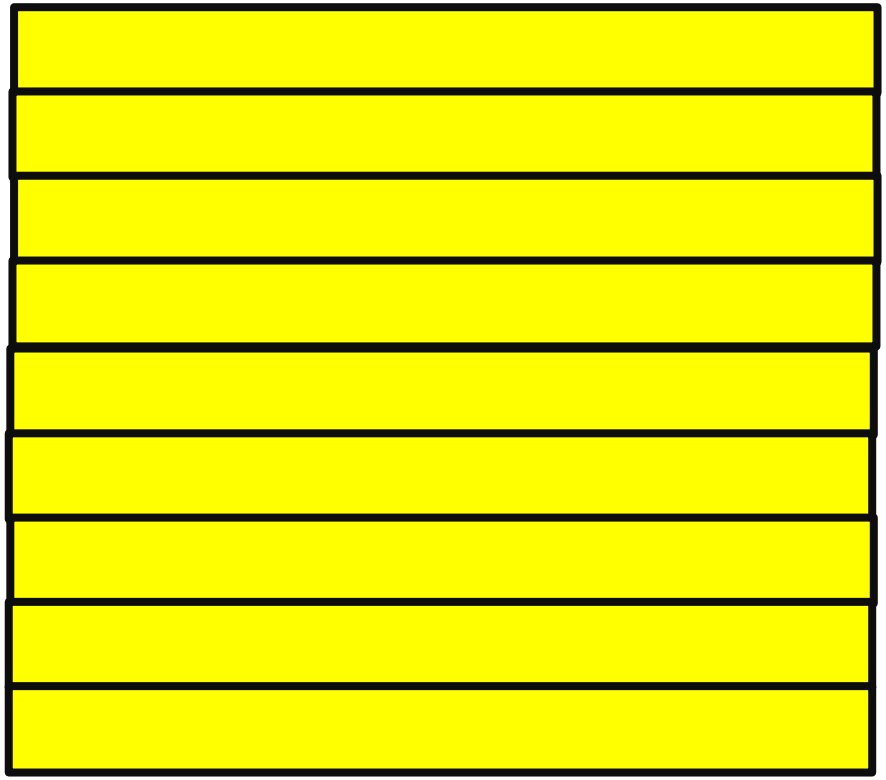

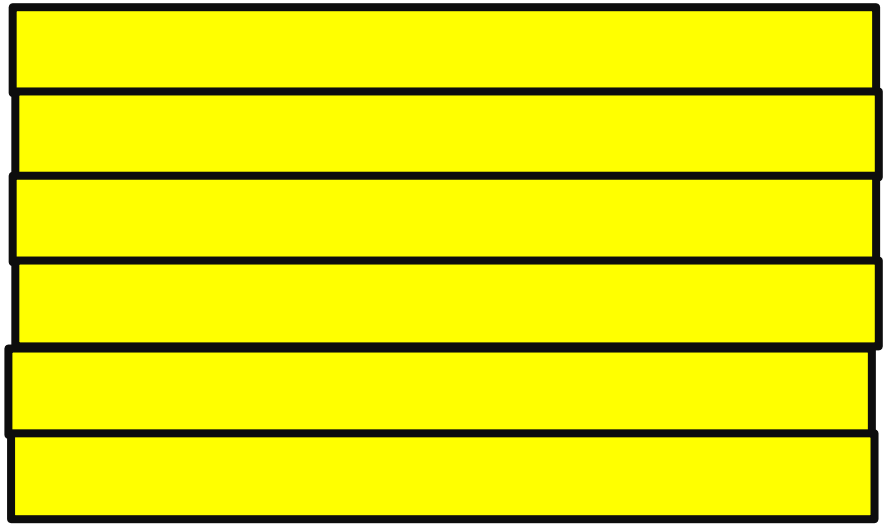

$$0 \bullet 9 + 0 \bullet 6$$

Adding Decimals

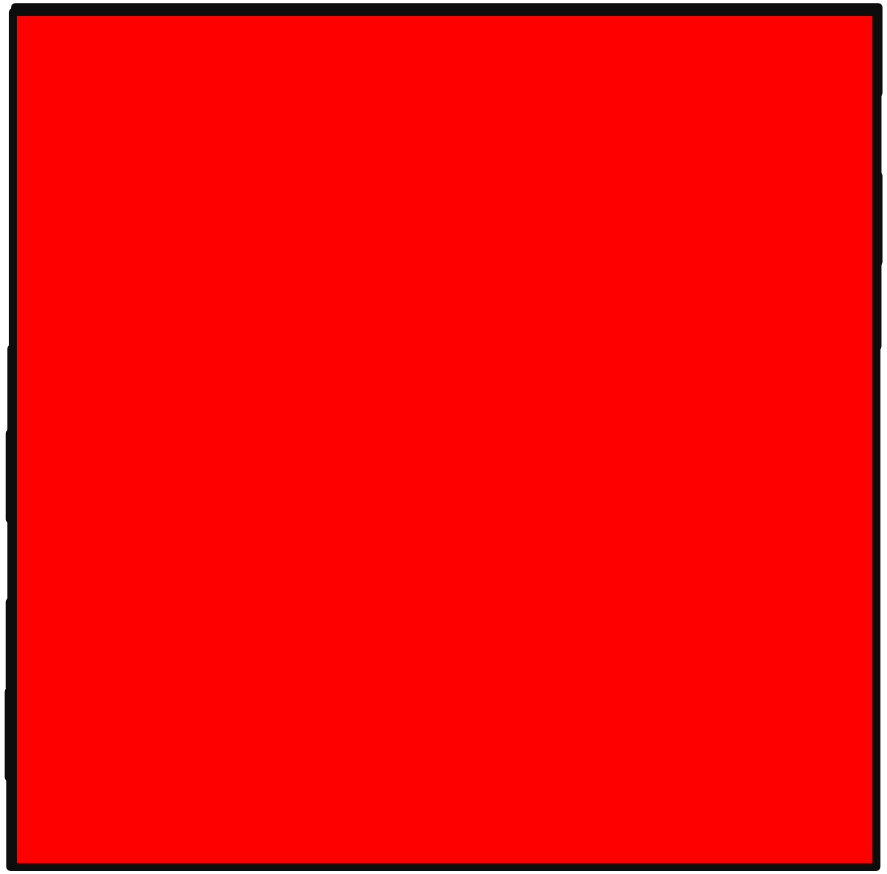

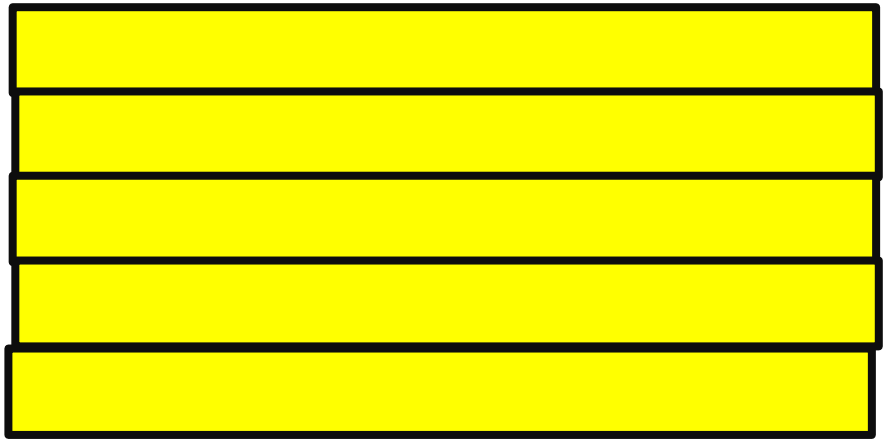

$0 \bullet 9 + 0 \bullet 6$

$1 \bullet 5$

Adding Decimals

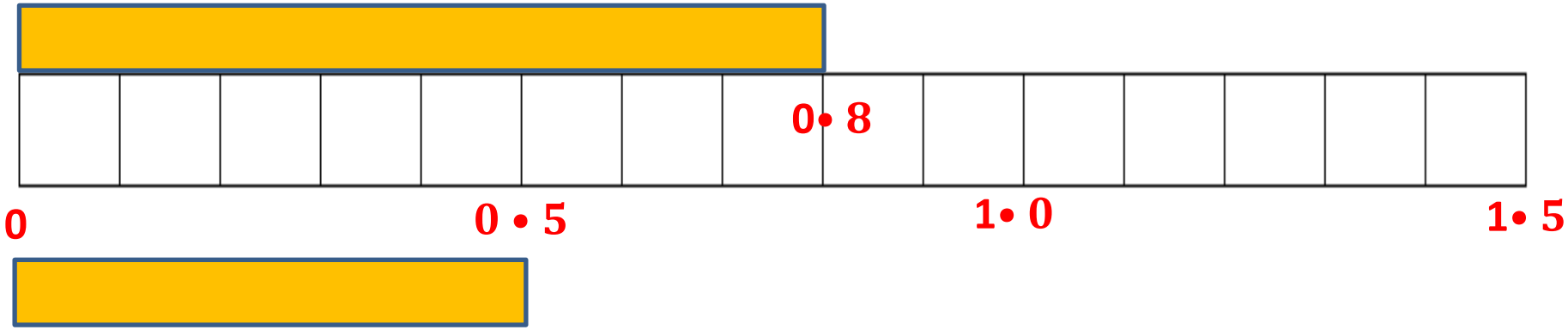

James has a piece of wood that measure 0.8m. He joins another piece that is 0.5 m long. How long is the new piece?

Adding Decimals

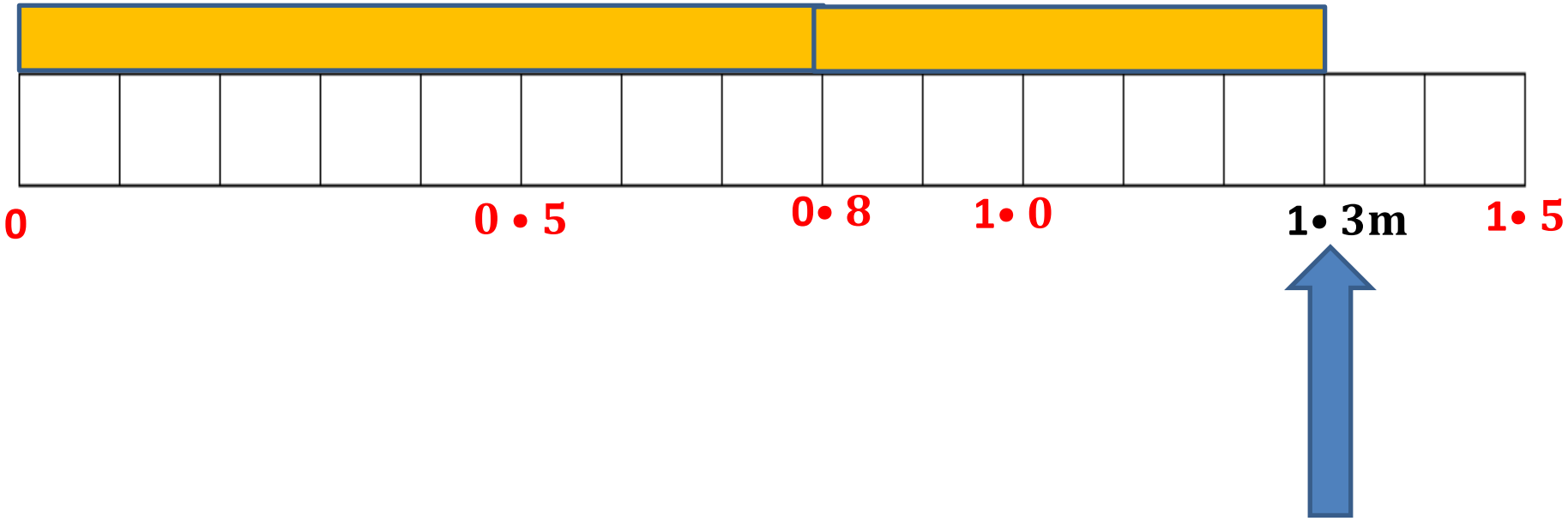

James has a piece of wood that measure 0.8m. He joins another piece that is 0.5 m long. How long is the new piece?

Slides and resources at

www.countonus.org.uk/learning-together/

#npfsmaths

count on us
inspire.innovate.educate

Slides and resources at
www.countonus.org.uk/learning-together/

#npfsmaths

YouTube

Follow us on Twitter and Facebook
@CountOnUsEd

the National Parent Forum of Scotland

count on us
inspire.innovate.educate

Thank You!

To help us continue to represent parents views, understand yours and your child's experiences of maths and numeracy, and to continue to improve the delivery of these sessions, we would appreciate your feedback.

https://www.surveymonkey.co.uk/r/learningtogetherfeedback

With support from Education Scotland and Scottish Government, building on themes emerging from the 'Making Maths Count' Group report

Education Scotland Foghlam Alba

MAKING MATHS COUNT

Scottish Government Riaghaltas na h-Alba gov.scot

Multiplying decimals by 10

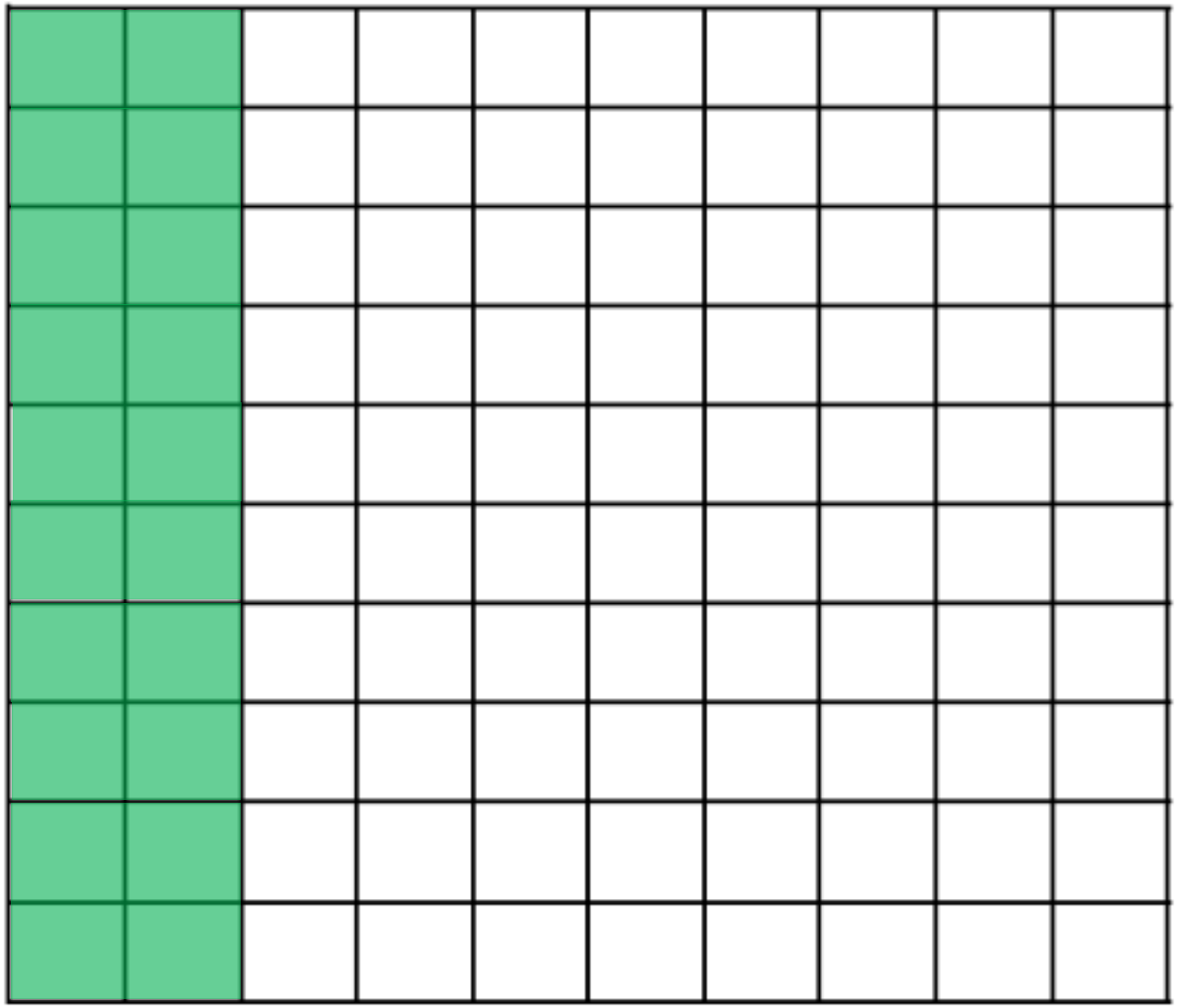

$$0 \bullet 02$$

$$0 \bullet 02 \times 10$$

$$= 0 \bullet 2$$

Multiplying decimals by 10

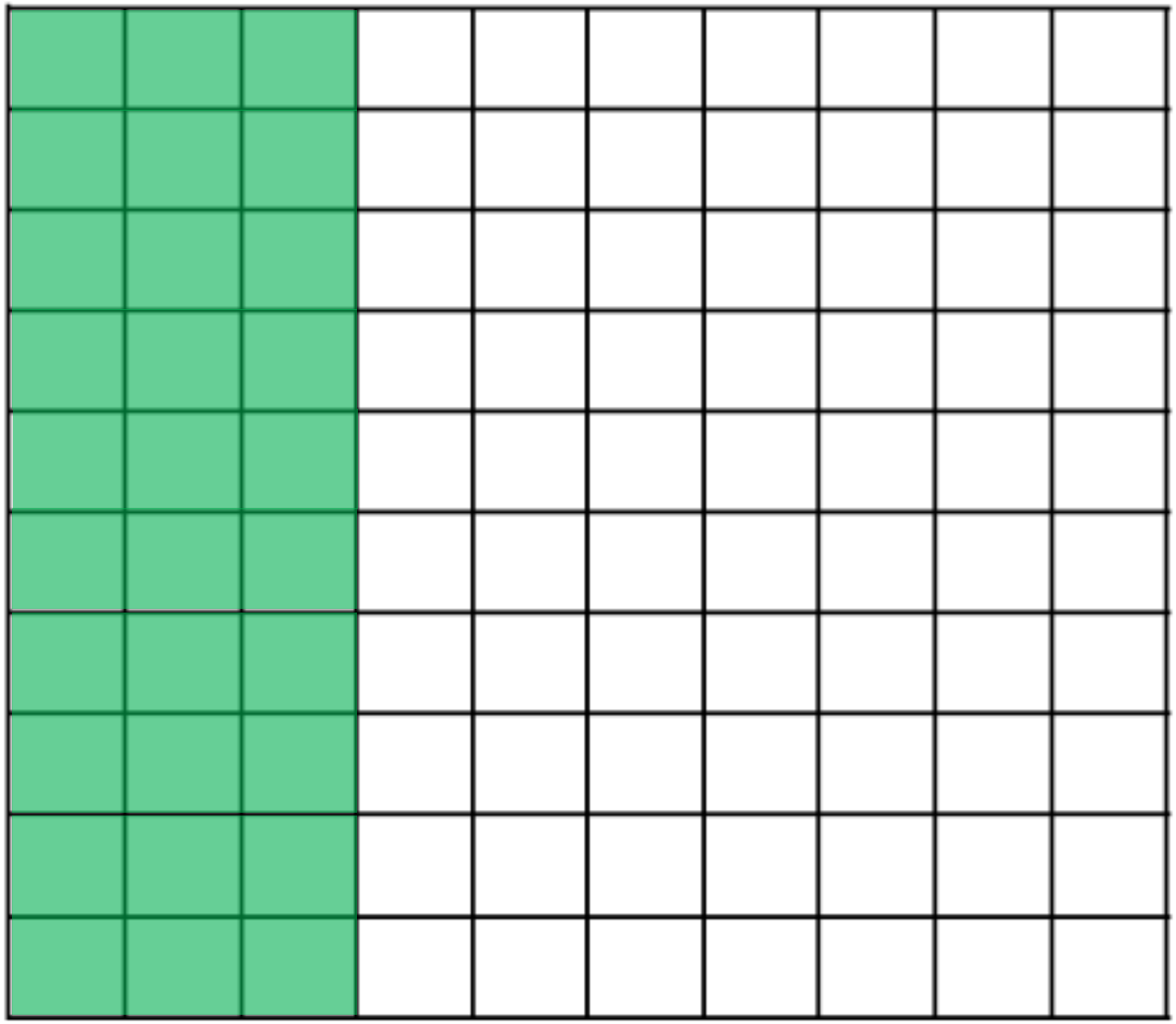

$$0 \bullet 03$$

$$0 \bullet 03 \times 10$$

$$= 0 \bullet 3$$

Multiplying decimals by 10

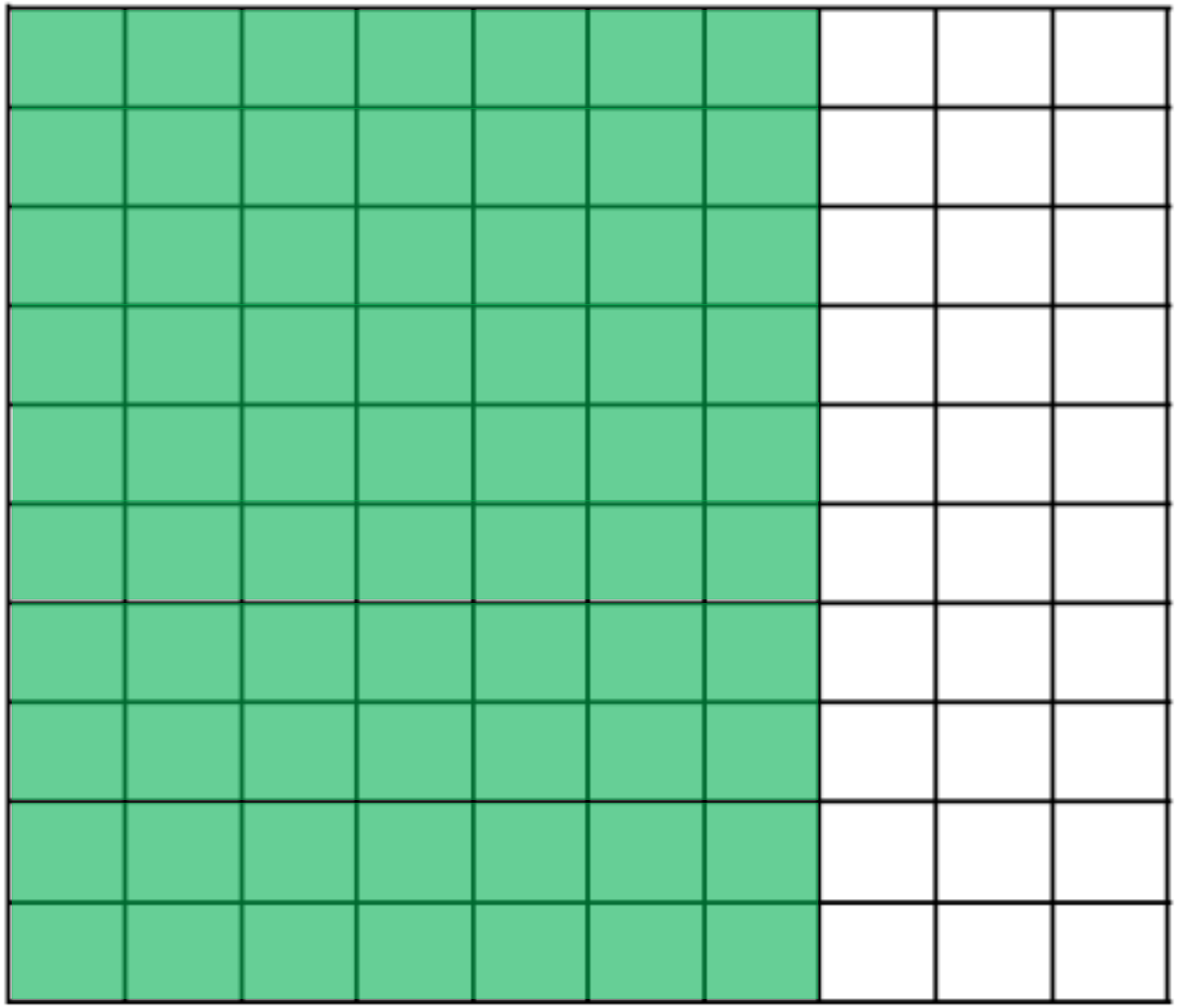

$$0 \bullet 07 \times 10$$
$$= 0 \bullet 7$$

Multiplying decimals by 100

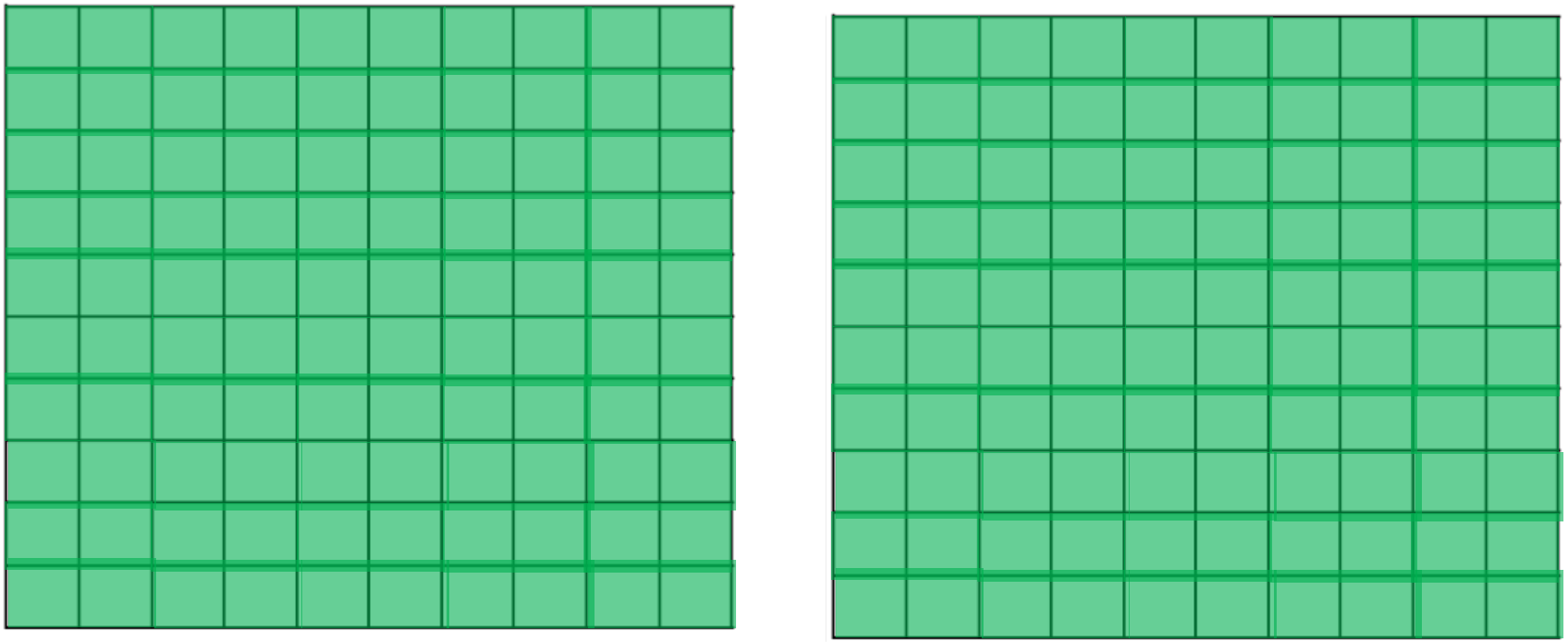

10 20 30 40 50 60 70 80 90 100

$$0 \bullet 02 \times 100$$
$$= 2 \bullet 00$$

$$0 \bullet 02 \times 100 = 2$$

How would you do

90 + 50

90 + 10 + 40

140

How would you do

£0•90 + £0•50

£0•90 + £0•10 + £0•40

£1•00 + £0•40

£1•40

Draw 9 dots in the 1st 10 frame

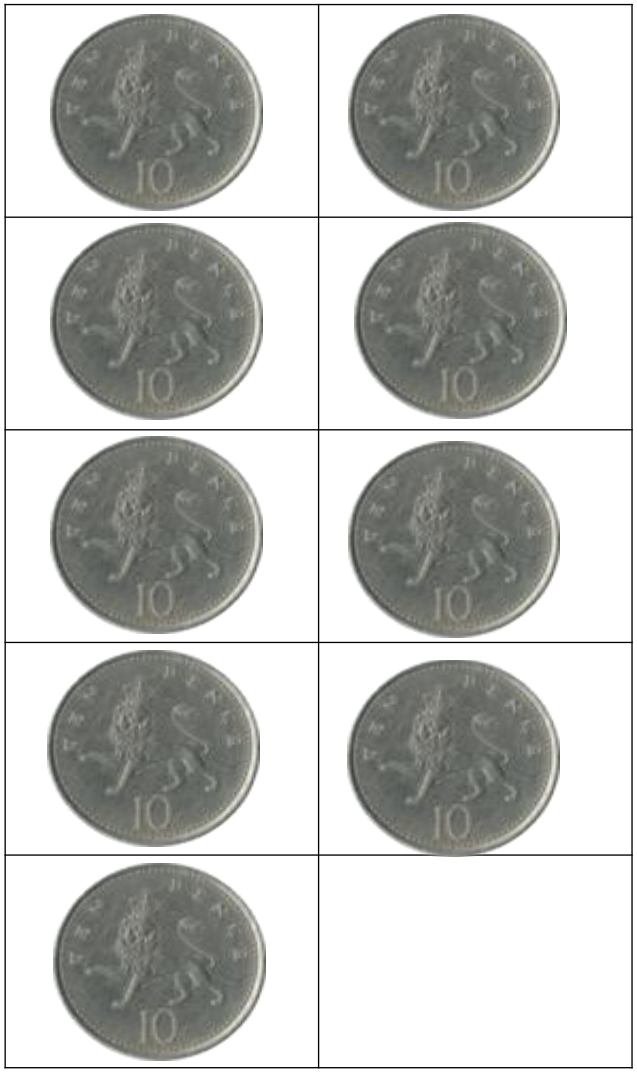

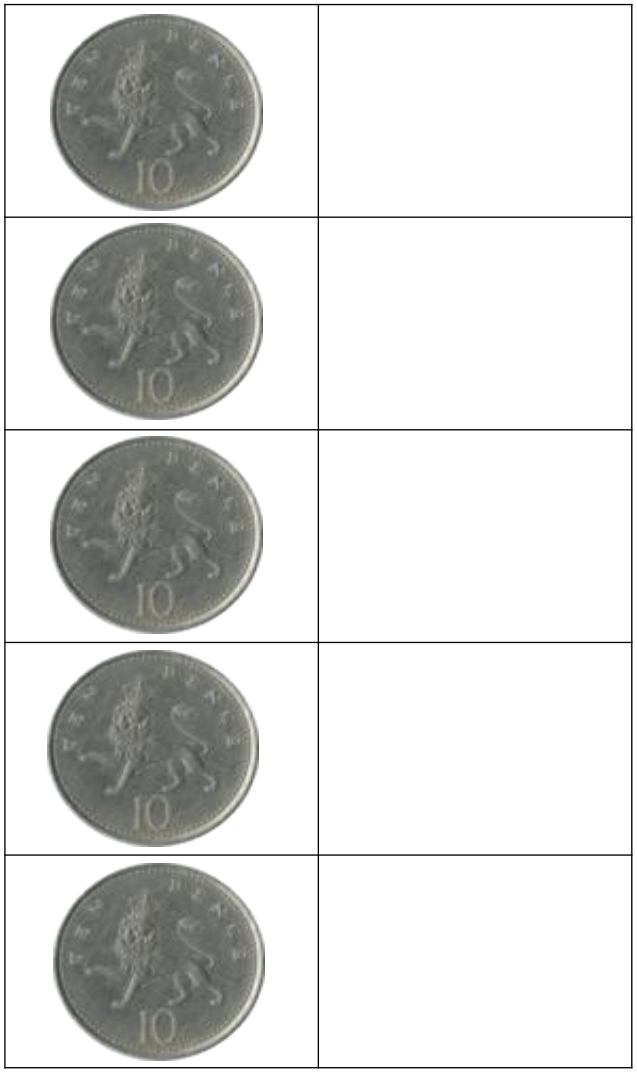

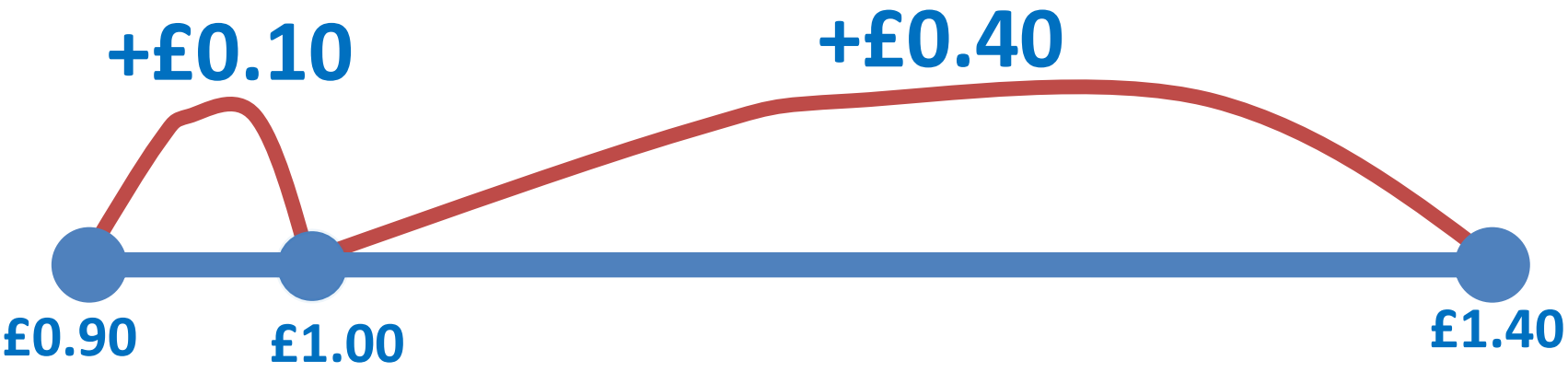
+£0.10
+£0.40
£0.90
£1.00
£1.40

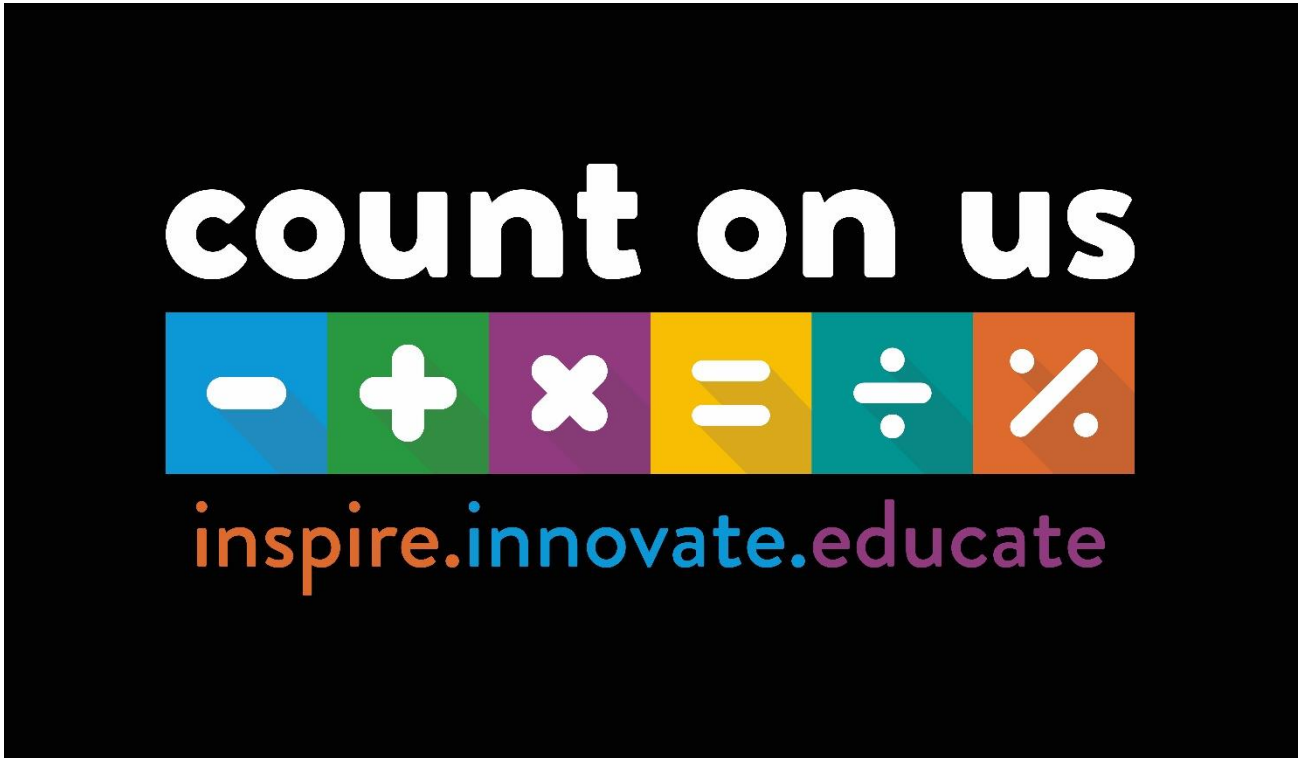

Twitter : @CountOnUsEd

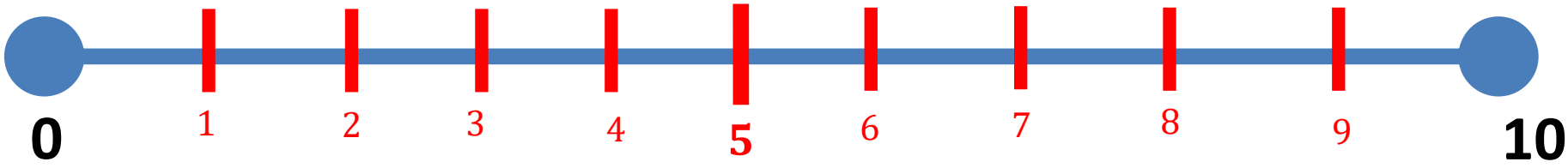
0
1
2
3
4
5
6
7
8
9
10

£1

£1

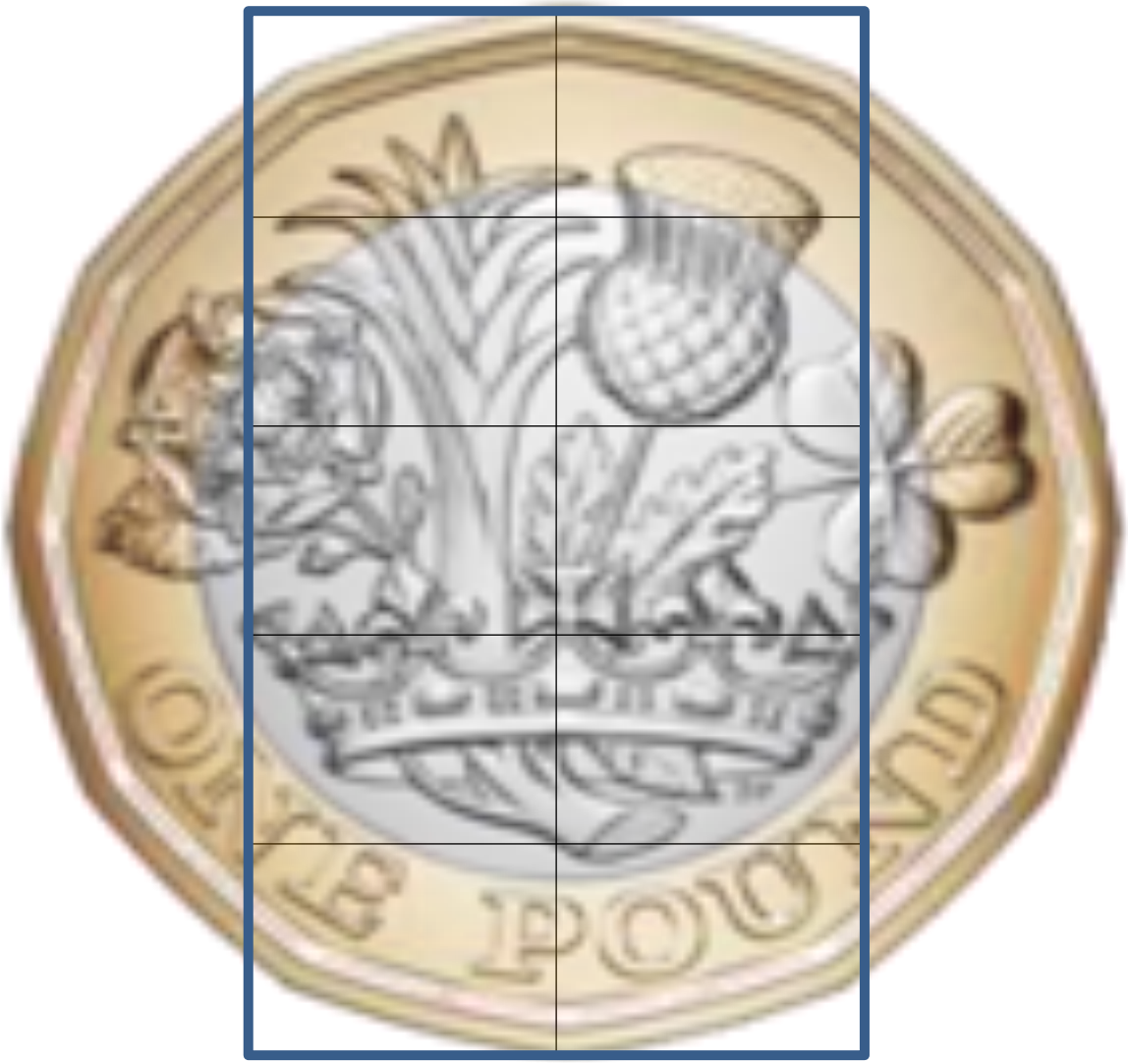

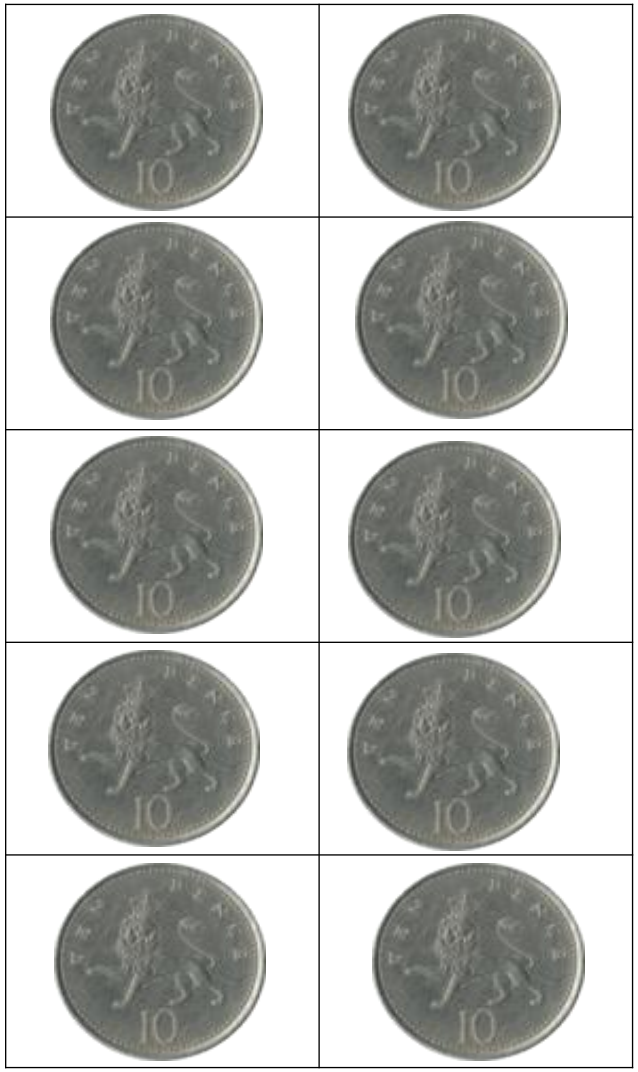

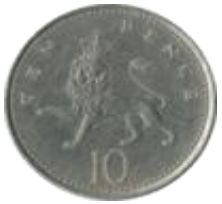	

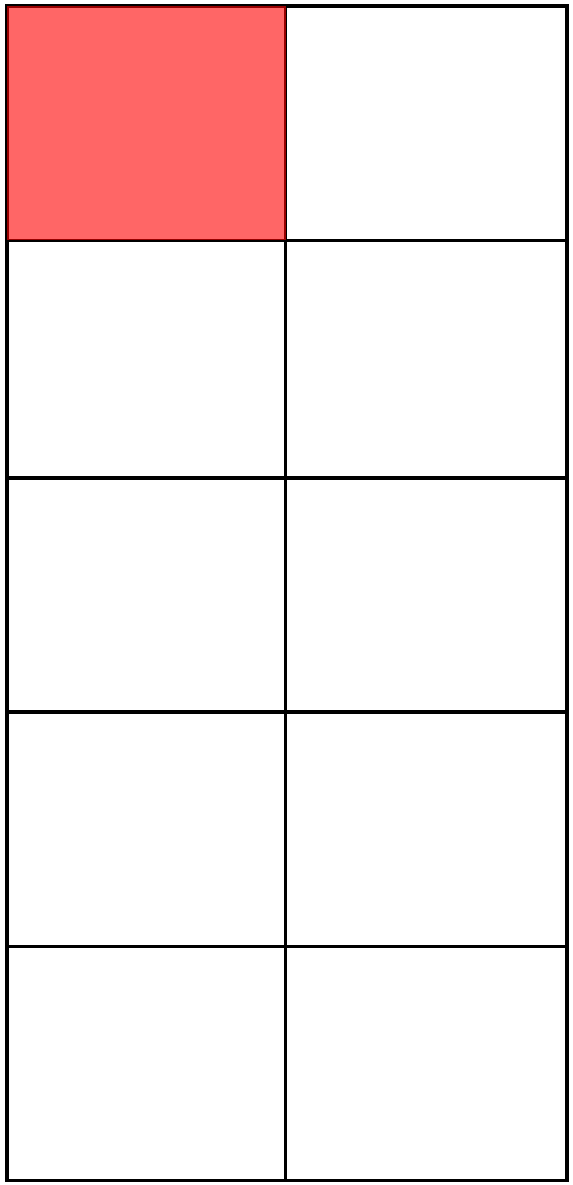

£1

= 10p

CountOnUsEd

£1

10p	60p
20p	70p
30p	80p
40p	90p
50p	100p

CountOnUsEd

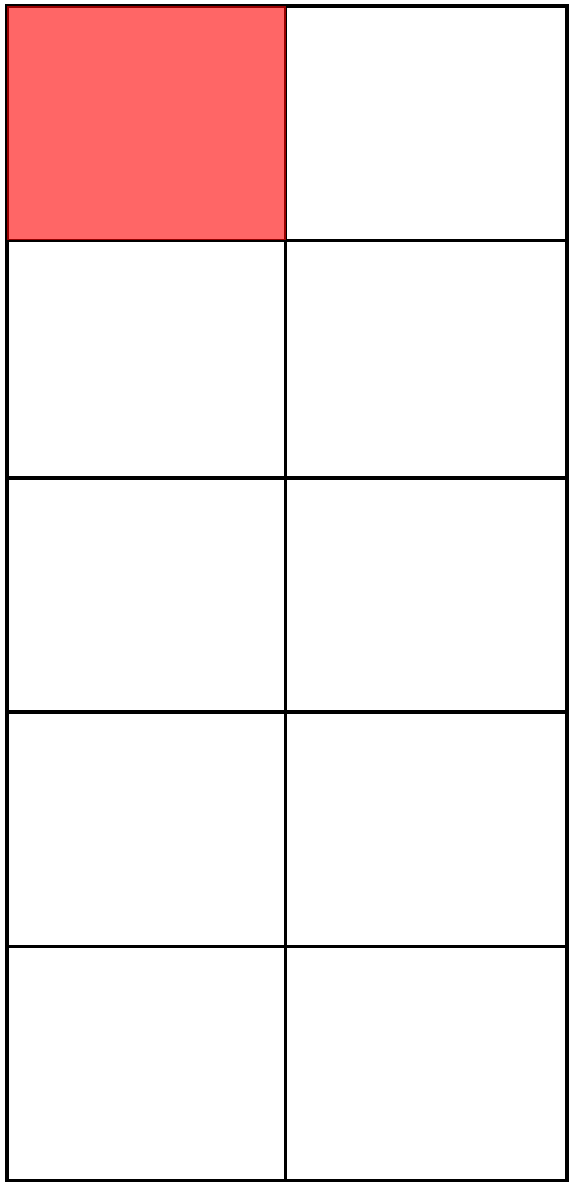

£1

£0.10

CountOnUsEd

£1

£0.10	£0.60
£0.20	£0.70
£0.30	£0.80
£0.40	£0.90
£0.50	£1.00

CountOnUsEd

= £1.20

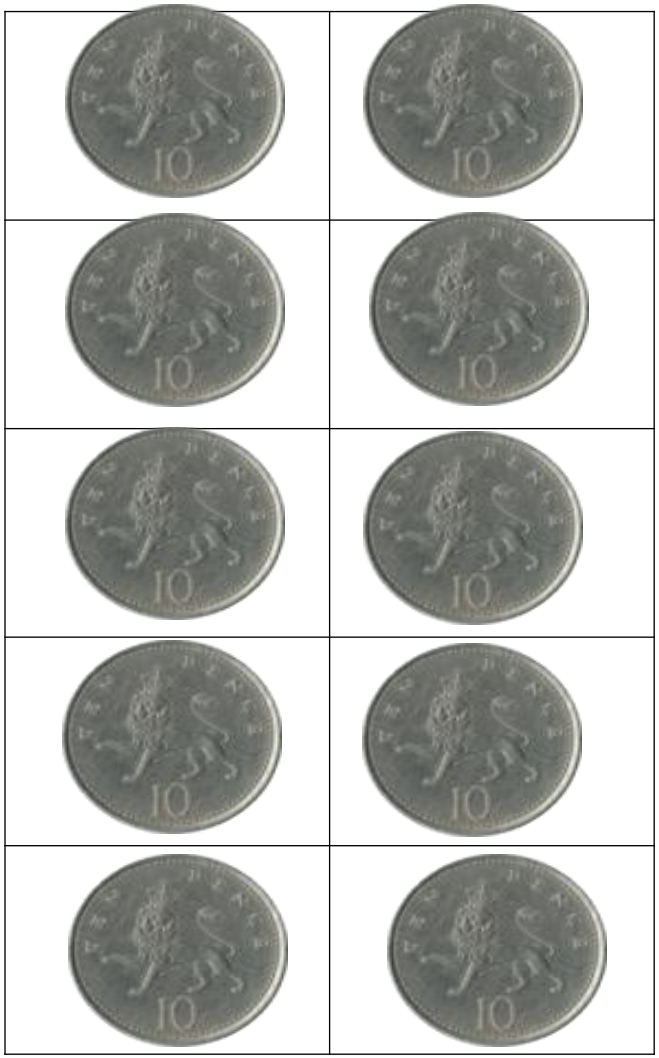

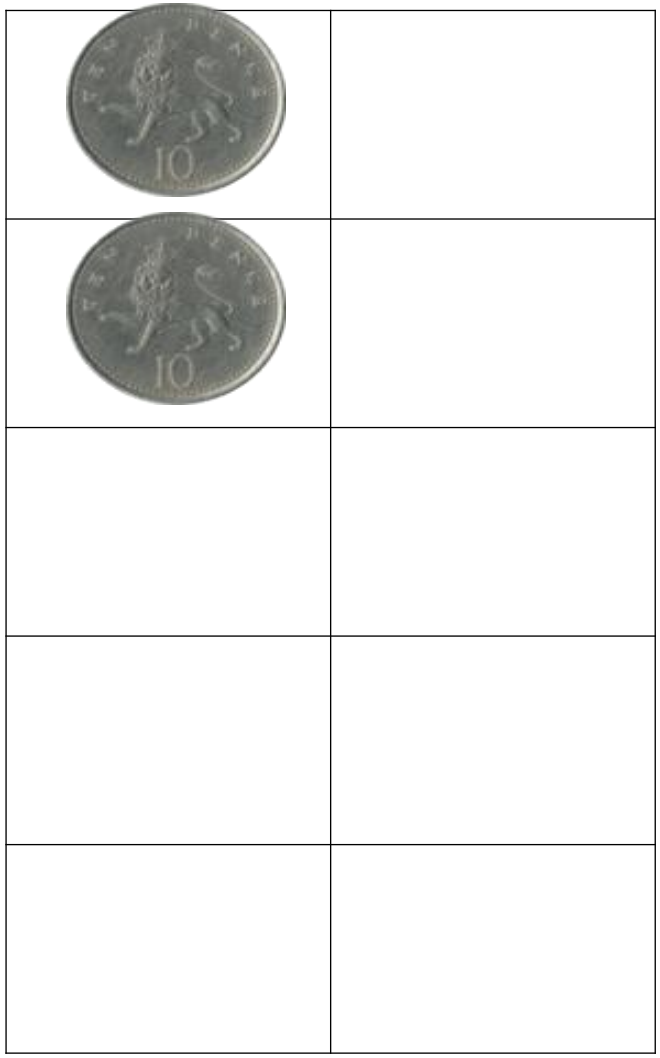

= £2.30

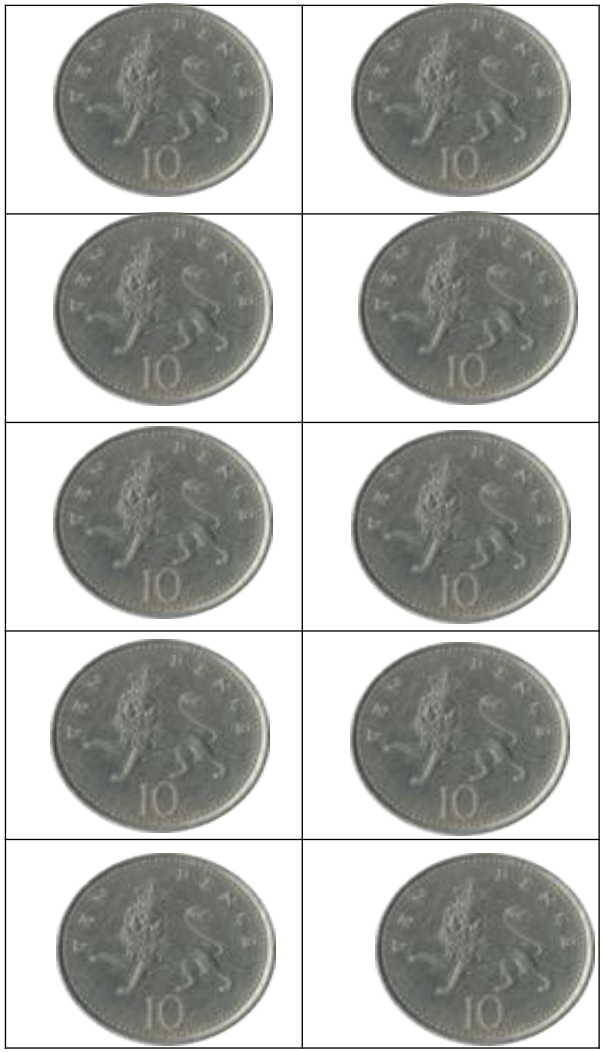

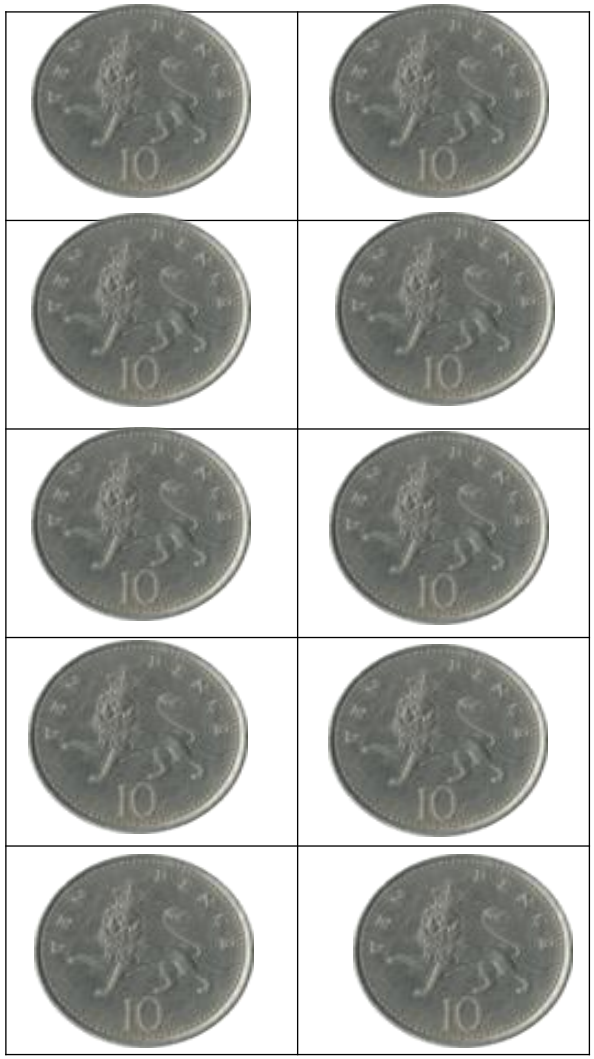

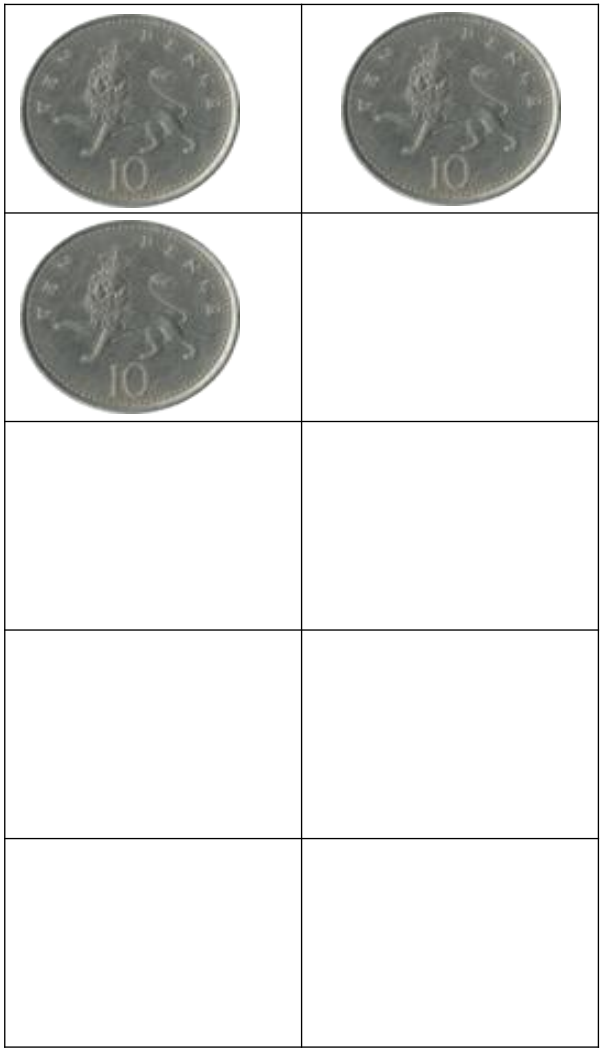

The Big Grid = £1

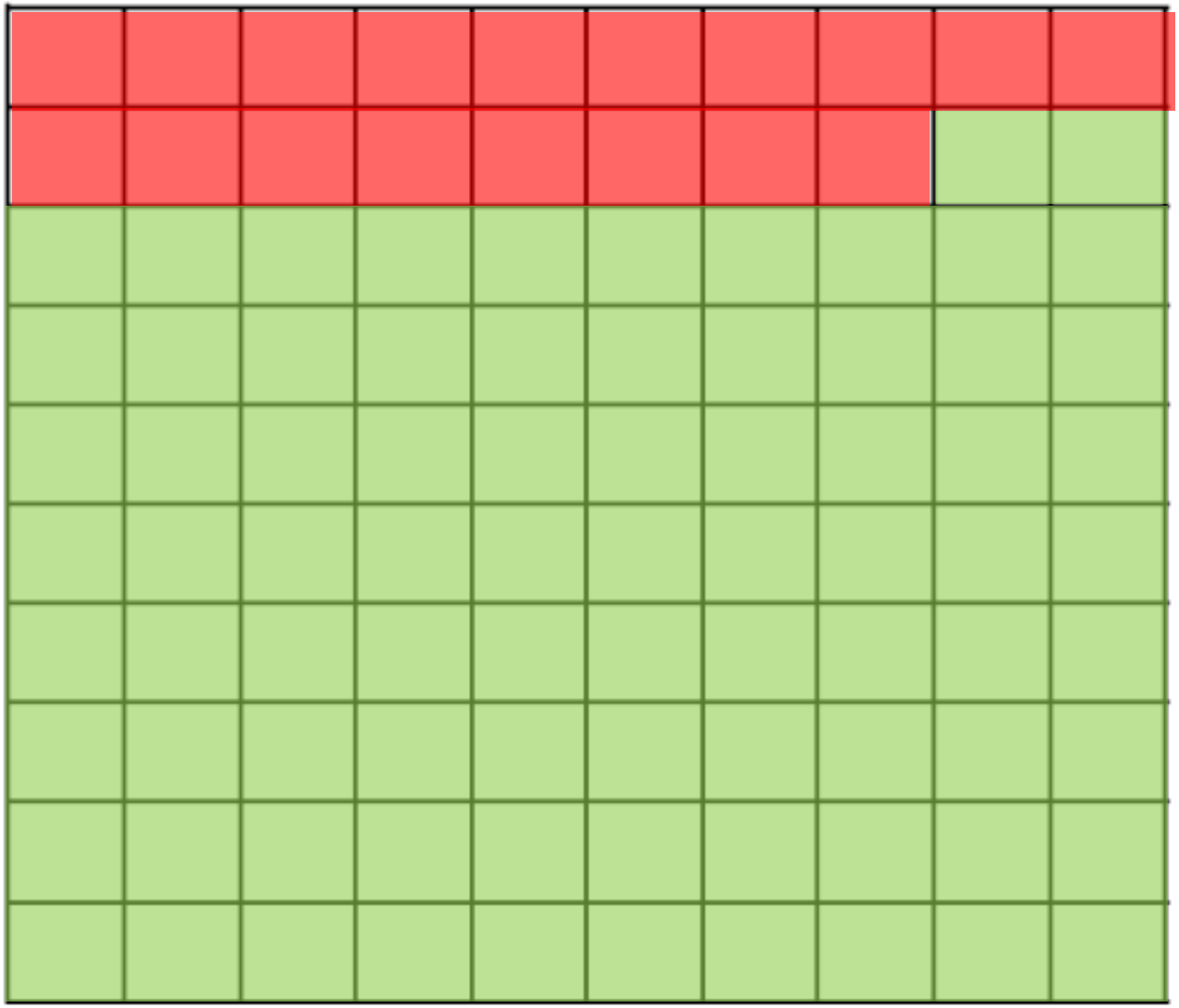

= £0.18

= £0.82

1p
= £0.01

The Big Grid = £1

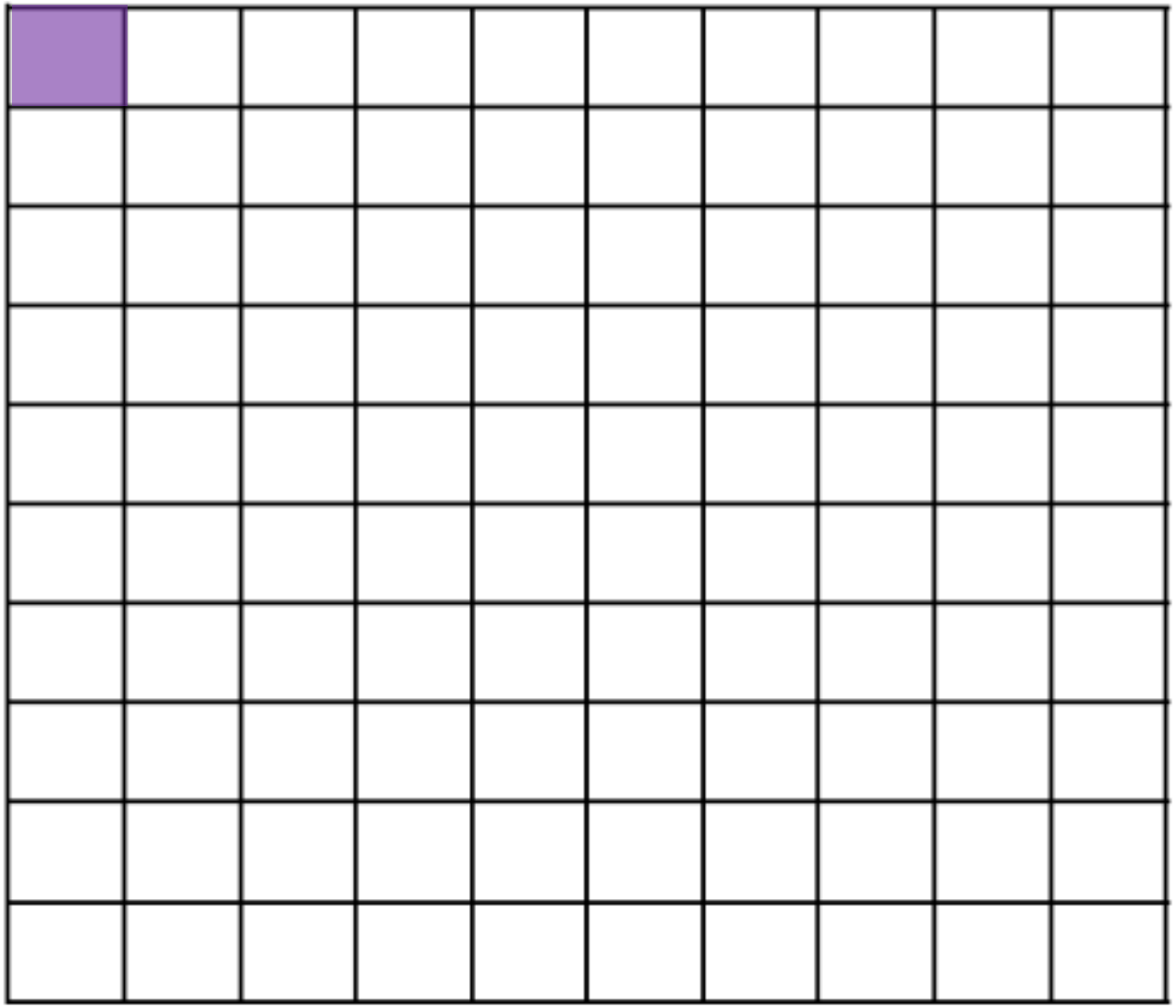